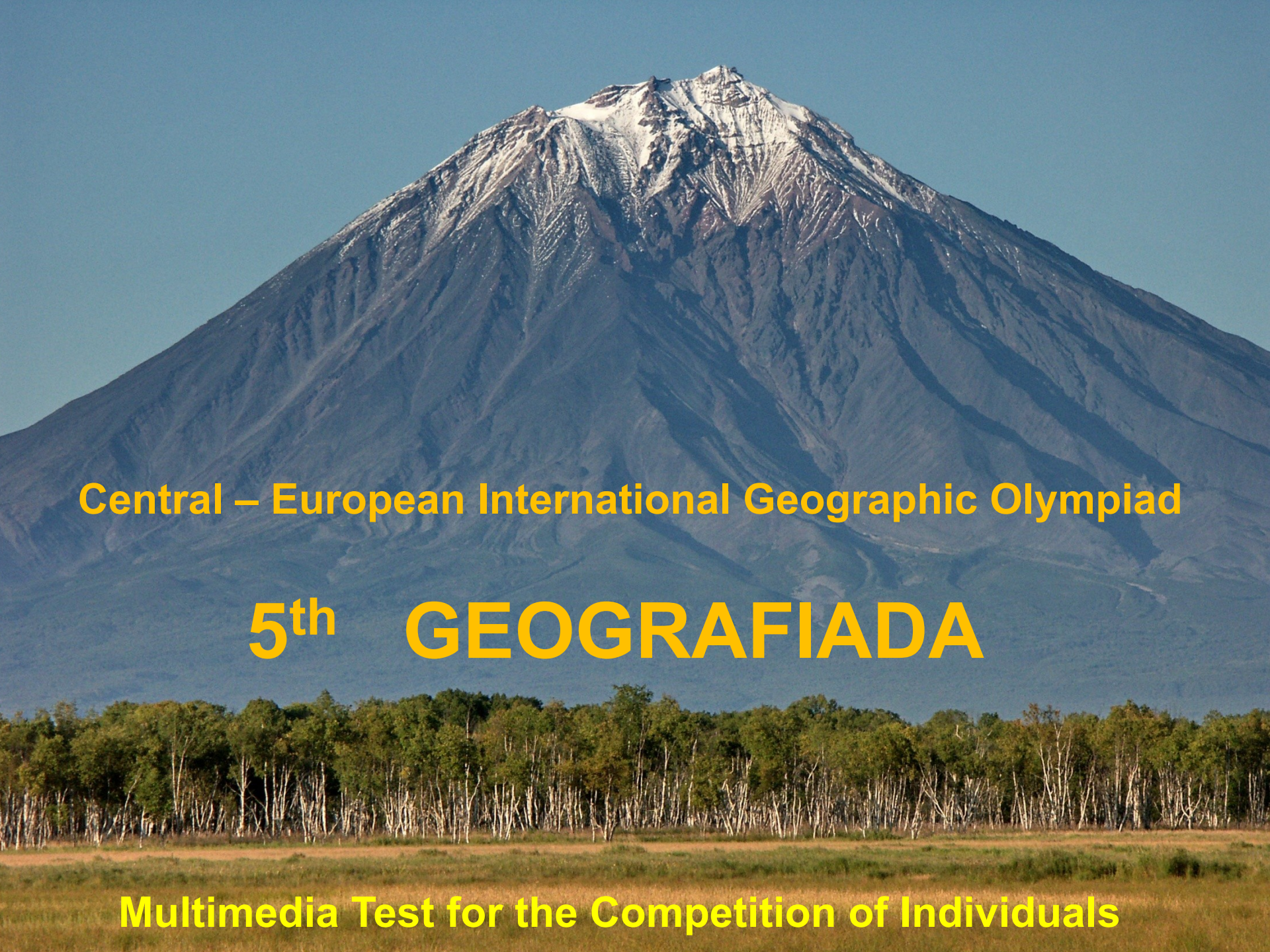

Central – European International Geographic Olympiad

5th GEOGRAFIADA

Multimedia Test for the Competition of Individuals

Competition rules:

- **The multimedia test contents 25 questions.**
- **Duration of the test completing is 37,5 minutes. Every slide will be shown on the screen for 1,5 minutes only.**
- **Answering the questions are based on the selection of the correct answer from the given offer.**
- **Answers will be evaluated using a point system. Each answer has same value in points.**

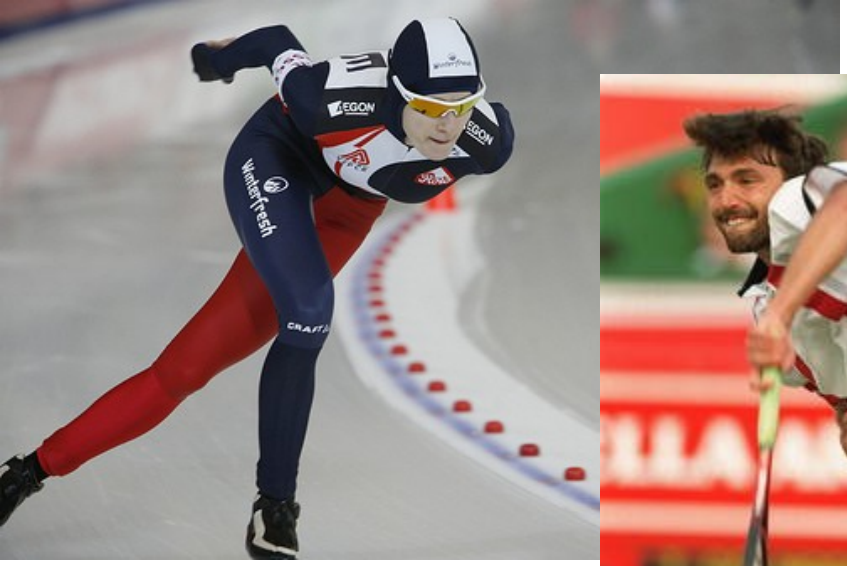

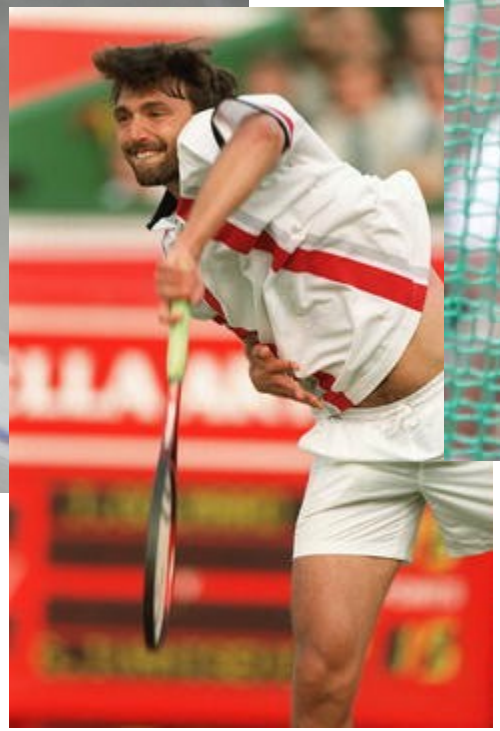

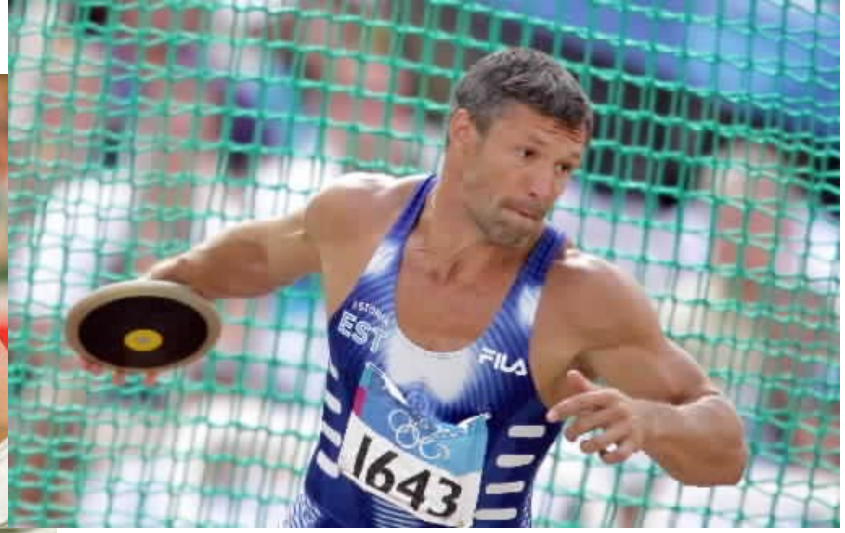

Question 1

Which combination of names of famous sportsmen and sportswomen shown in pictures is correct?

a) Yelena Isinbayev, Novak Djokovič, Erki Nool
b) Erki Nool, Petra Majdič, Arturs Irbe
c) Martina Sáblíková, Goran Ivanišević, Erki Nool
d) Adrian Mutu, Goran Ivanševič, Yelena Isinbayev

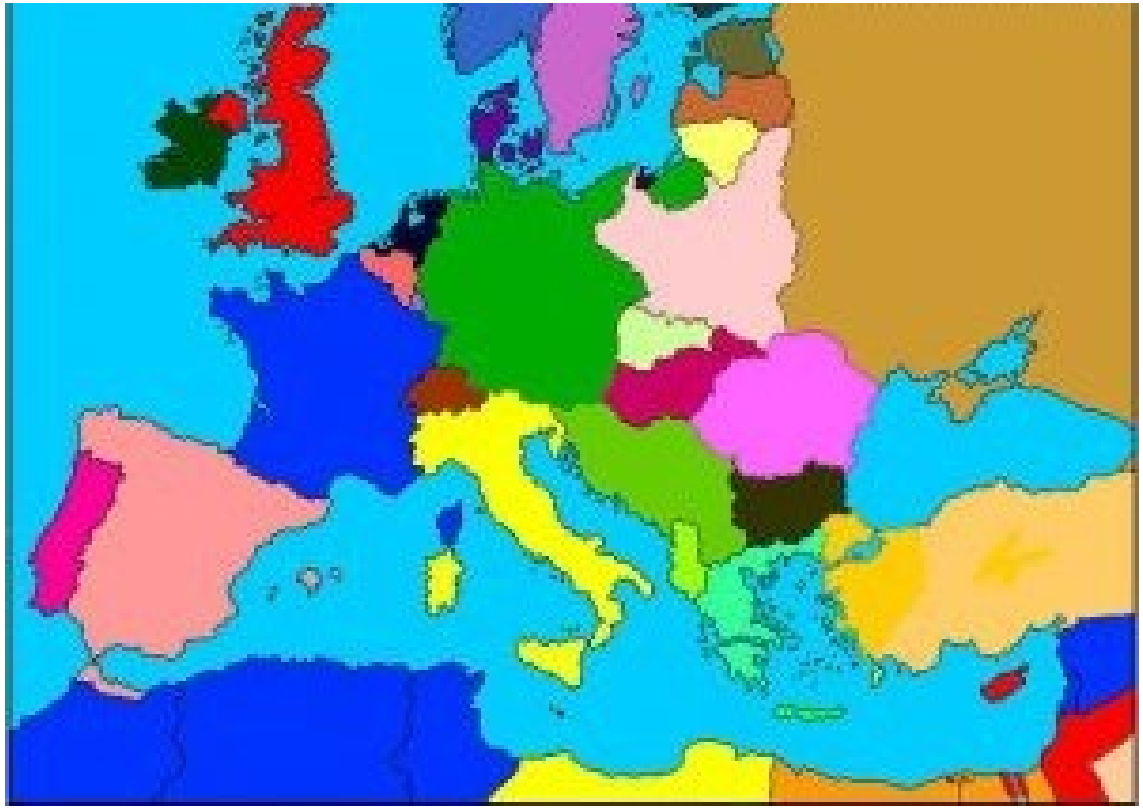

The figure shows political organization in Europe in:

a) 1902
b) 1921
c) 1939
d) 1948

Question 2

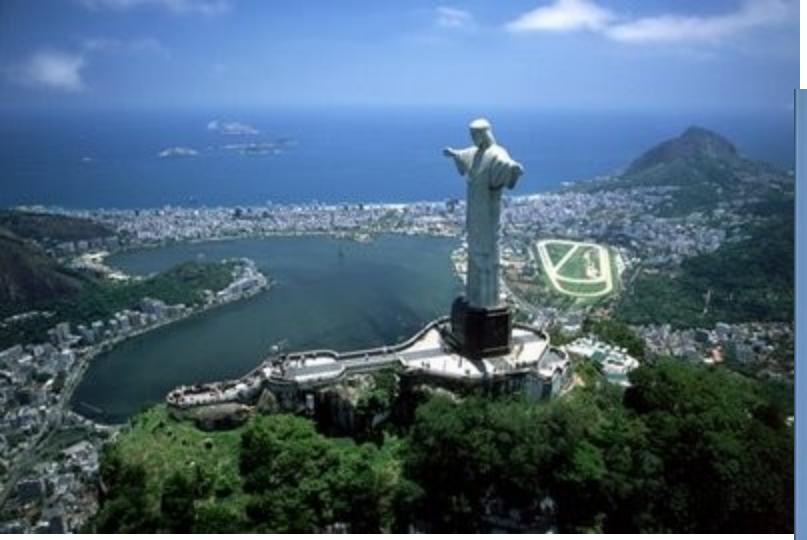

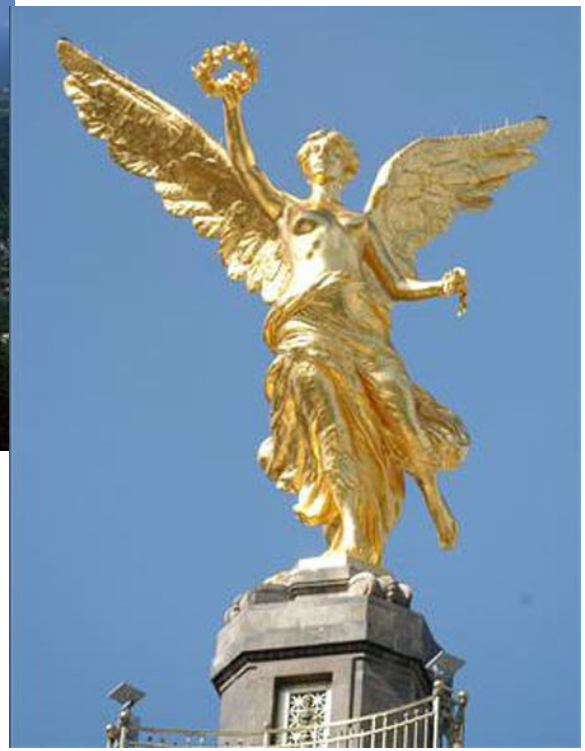

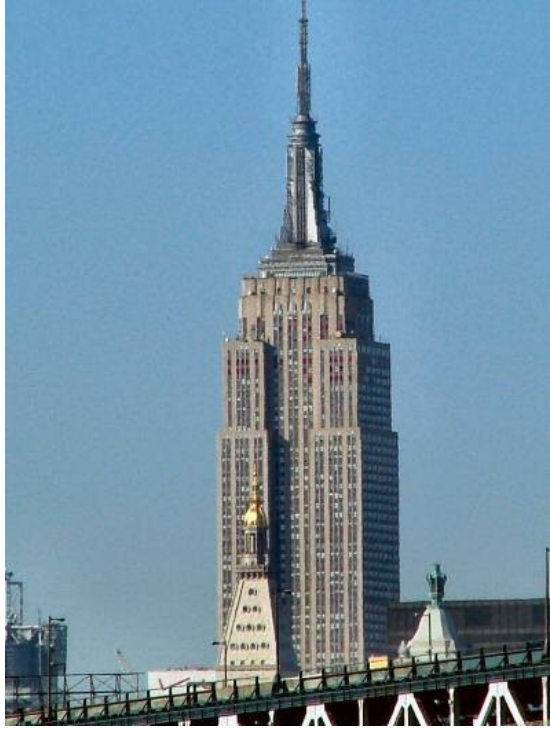

Which American town listed below is not shown in the picture?

a) Rio de Janeiro
b) Ciudad de México
c) Washington, D. C.
d) New York

Question 3

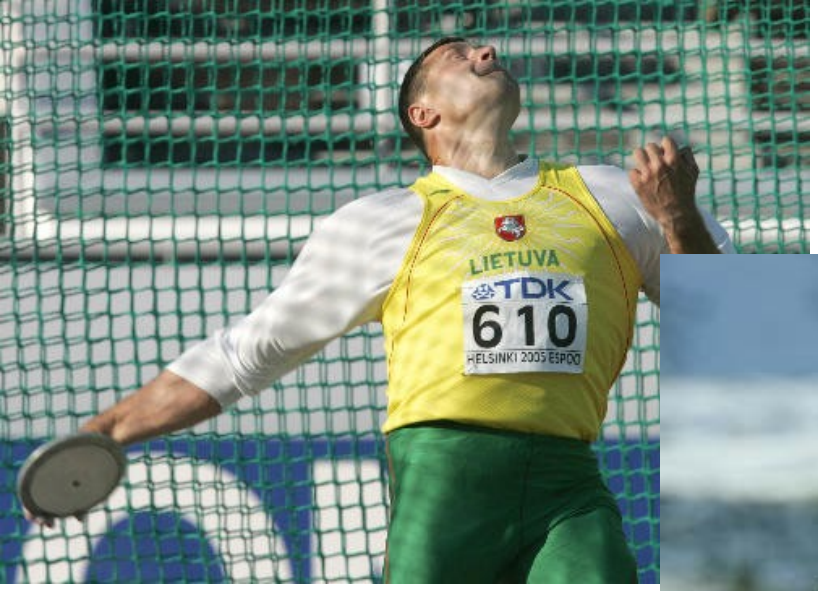

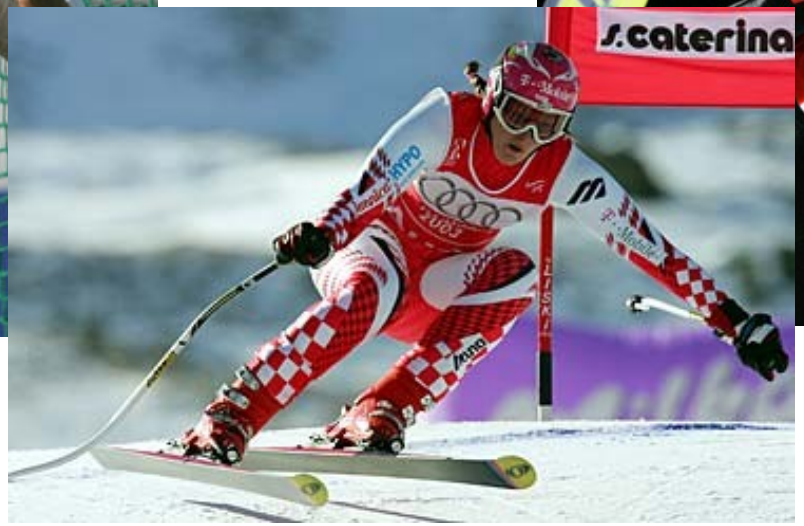

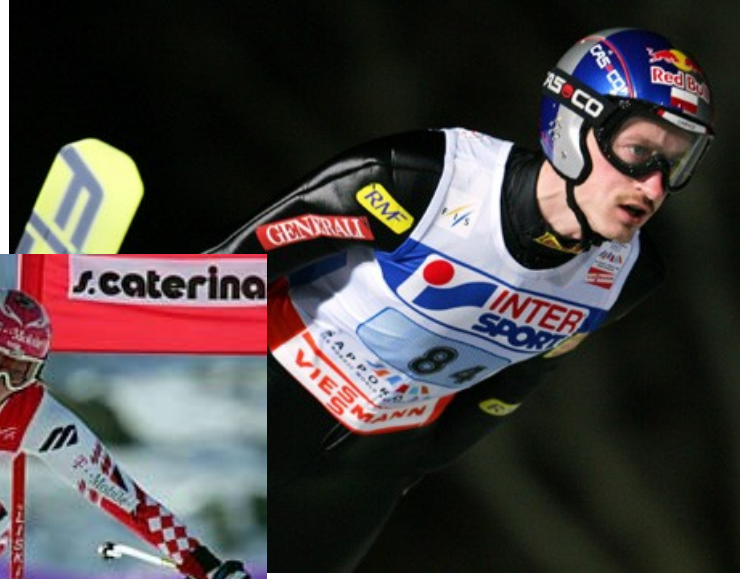

Question 4

Who from the sportsmen listed below is not shown in pictures?

a) Alexandr Ovechkin
b) Virgilius Alekna
c) Adam Malysz
d) Janica Kostelič

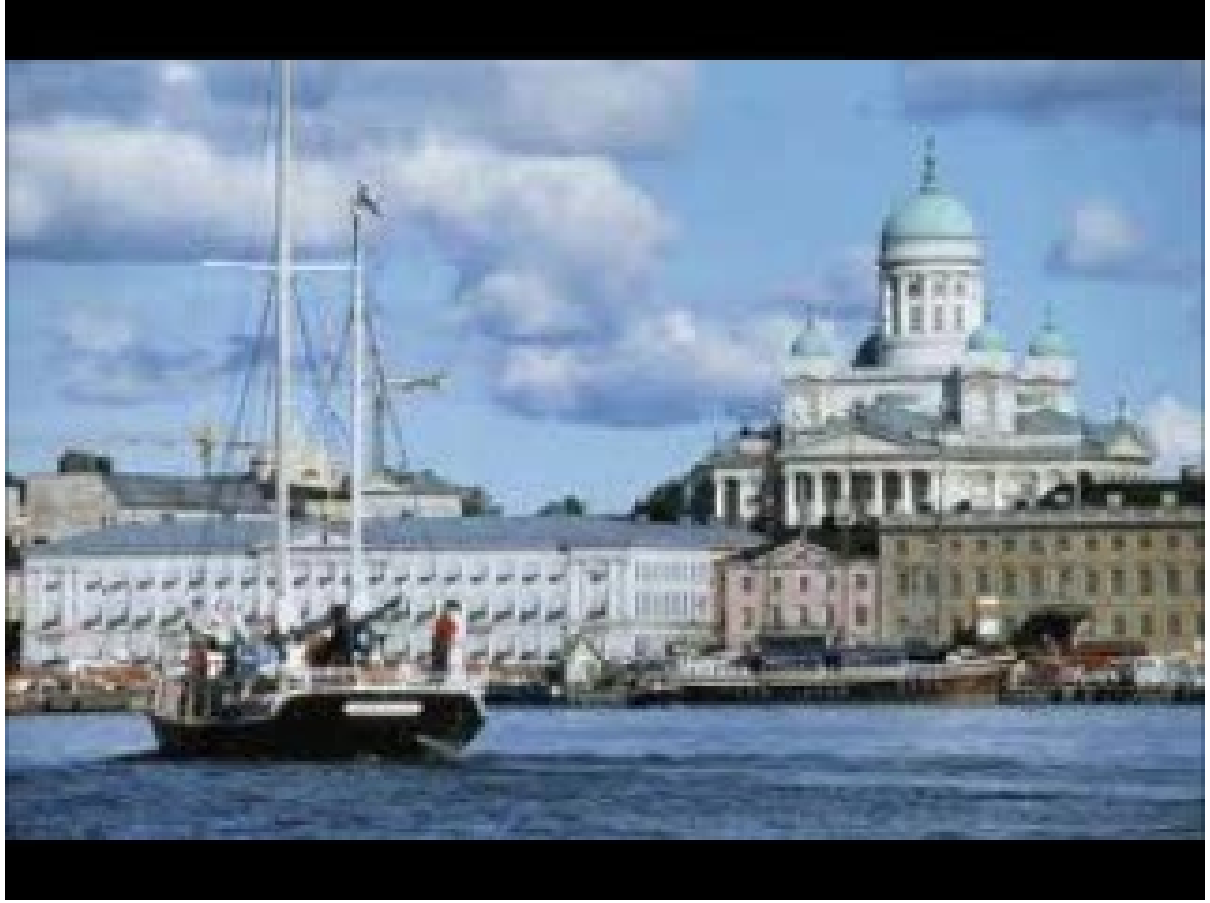

Which country is presented by the video clip?

a) Island
b) Canada
c) Sweden
d) Finland

Question 5

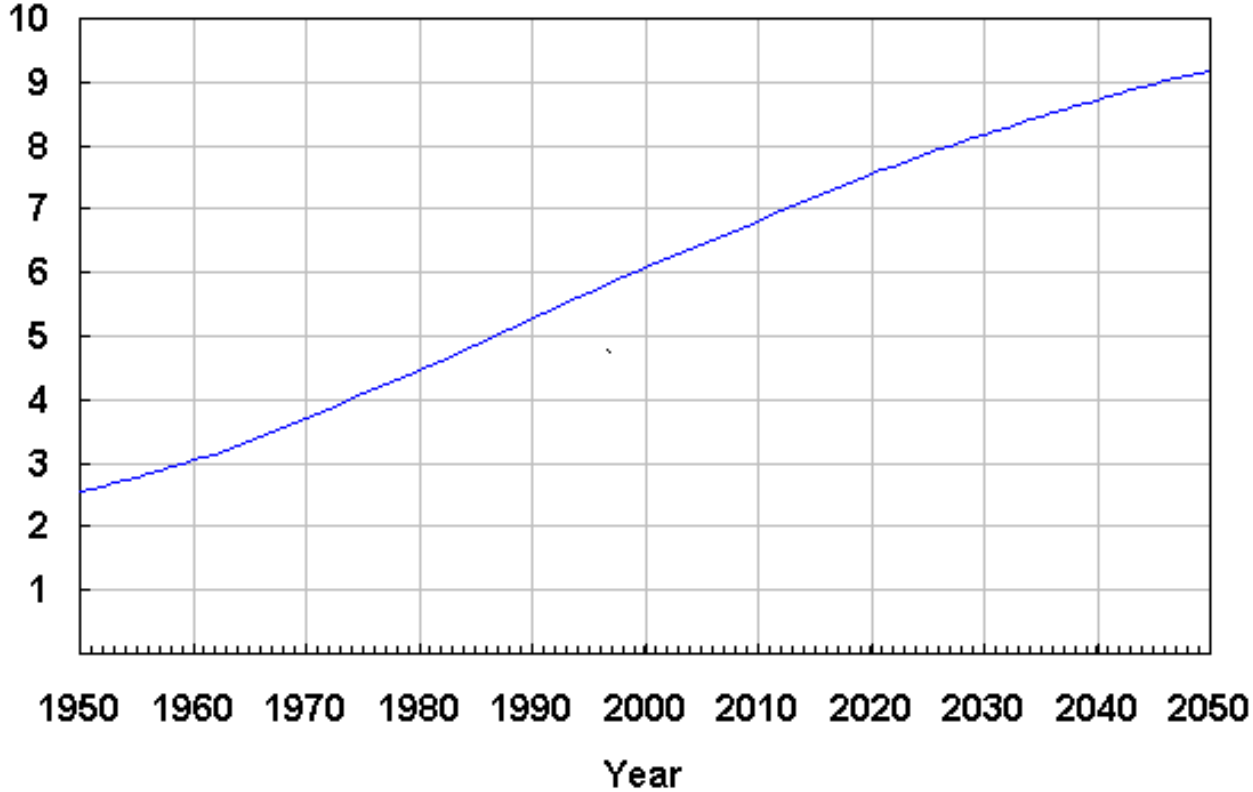

The graph above presents:

Question 6

a) rise of gold mining (in thousands t per year)
b) oil price on world market (in USD per liter)
c) growth of world population (in billions of people)
d) development of BDP of EU 15 (on 10^{14} EUR)

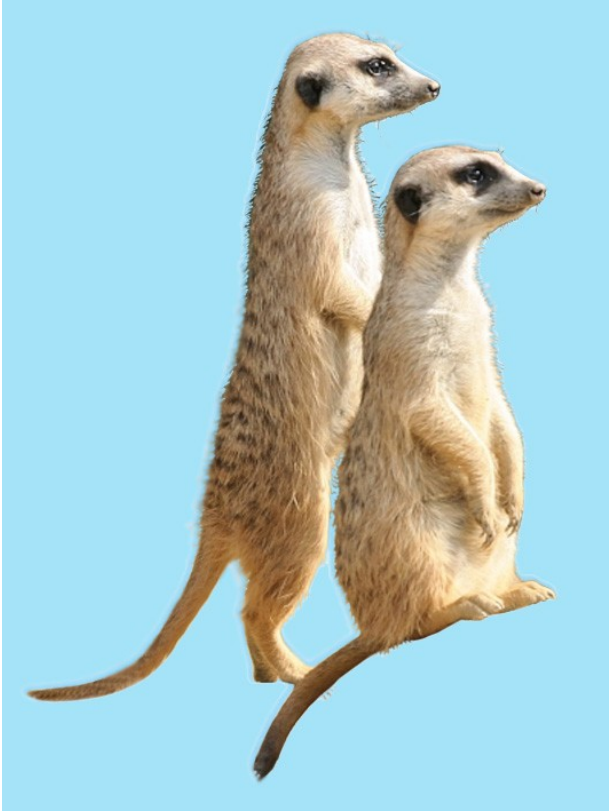

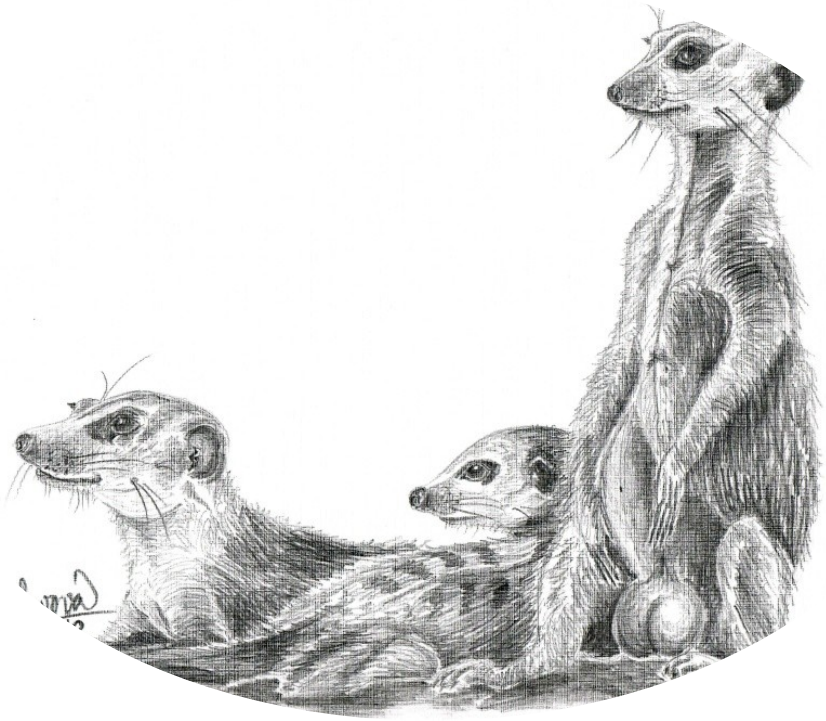

Animals shown in pictures live in:

a) Semi-desert and desert
b) tropical rain forest
c) subtropical evergreen forest
d) steppe

Question 7

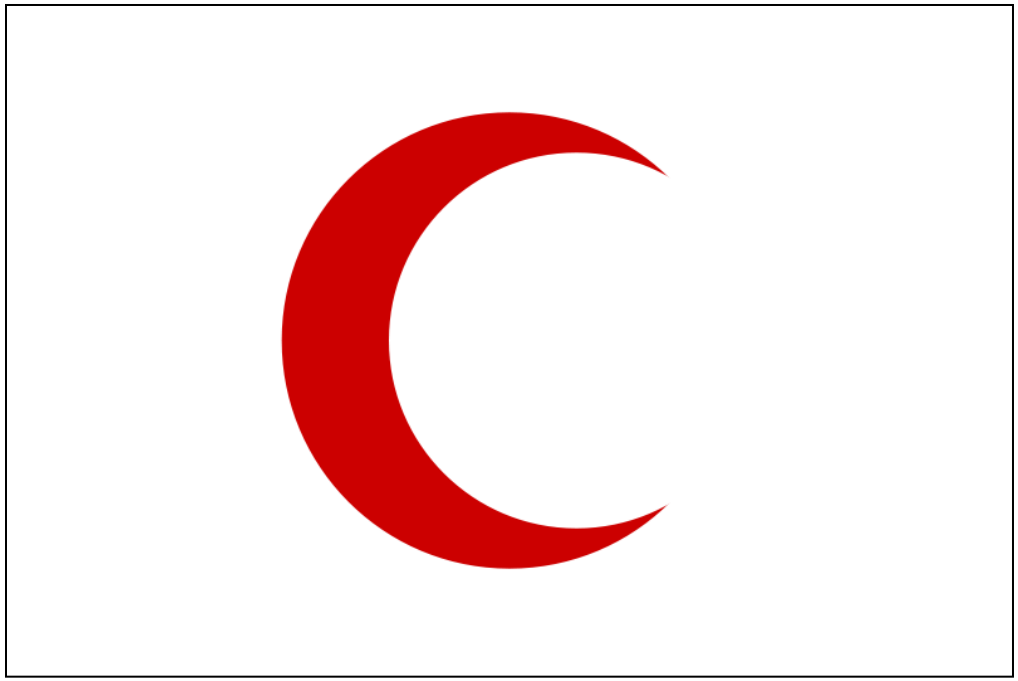

Question 8

This symbol is related to:

a) the flag of the Ottoman Empire
b) International Red Cross Organization
c) space Program of Iran
d) Fertile Crescent Countries Organization

Question 9

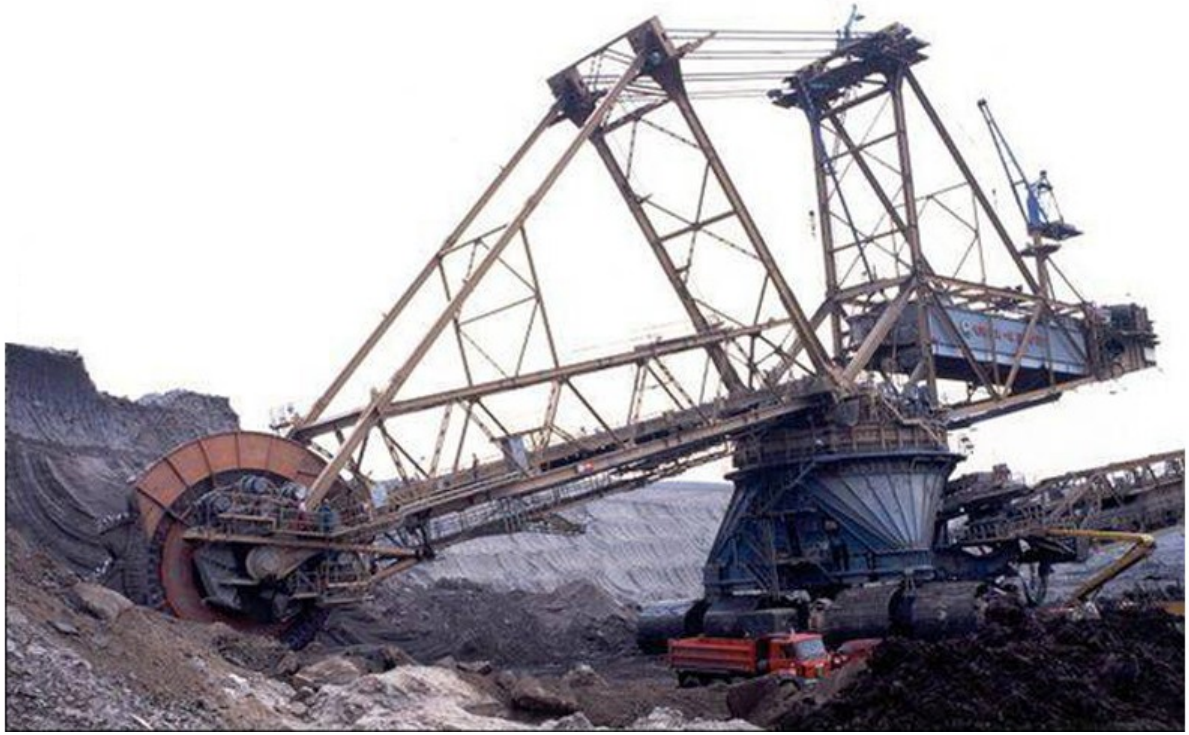

What mineral is being mined using technology shown in the picture?

a) sodium salt
b) lignite
c) uranium
d) black coal

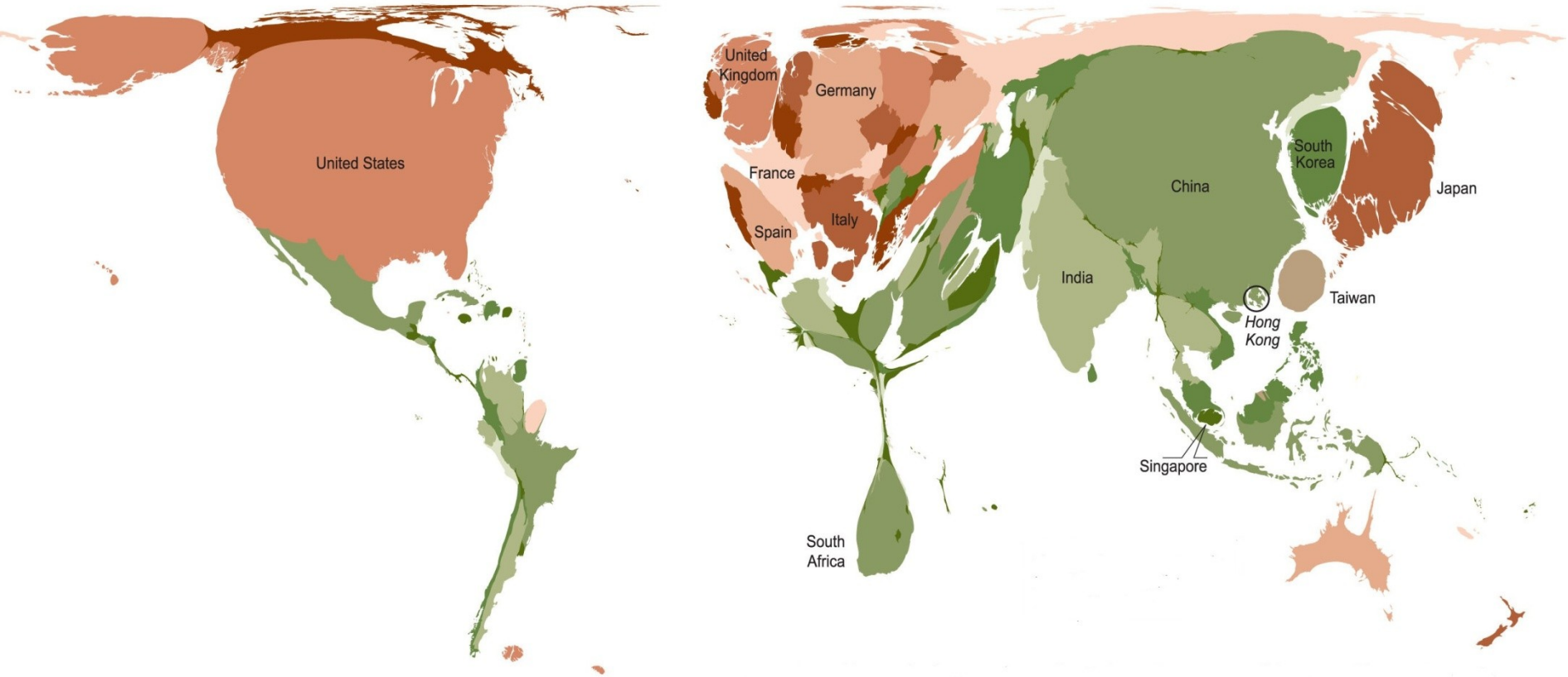

This anamorphosis presents:

Question 10

a) world population in 1970
b) millionnaire number (people owing more than 1 mil. USD) in 2006
c) industrial prodution of CO_2 in 2004
d) number WW2 victims in individual countries

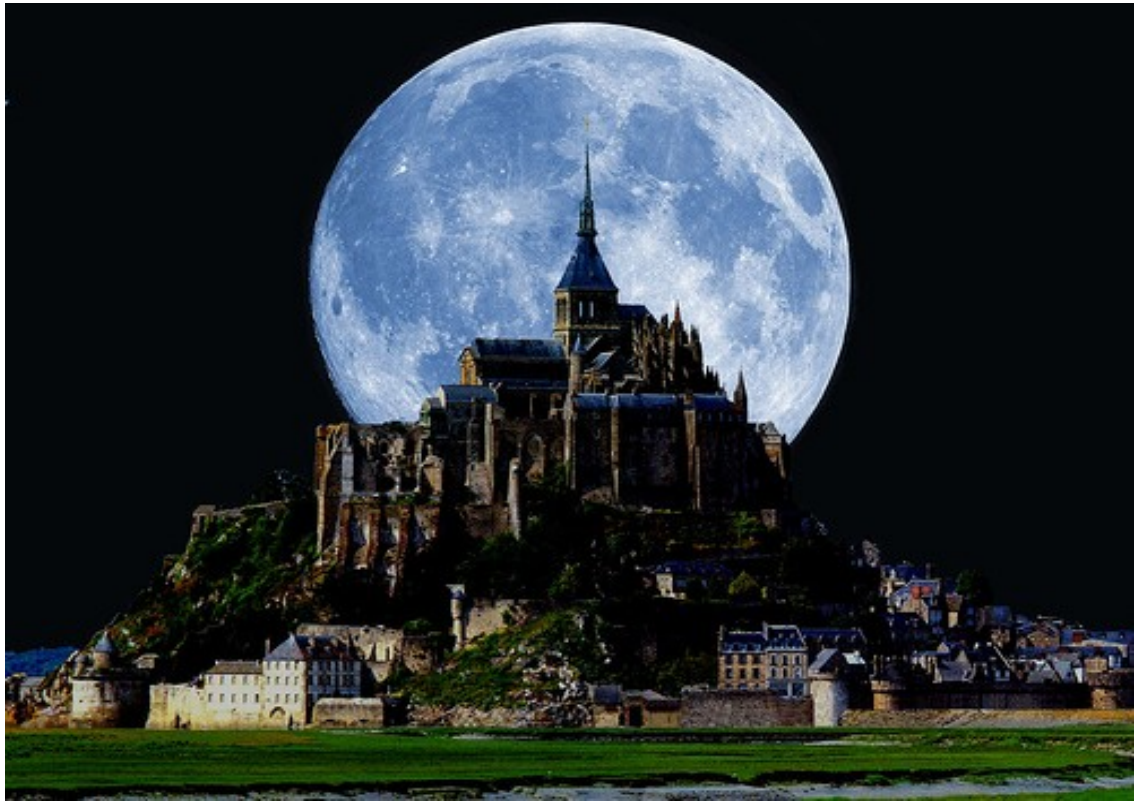

What is the name of the famous French heritage shown in the picture?

a) Pont du Gard
b) Versailles
c) Mont Saint Michel
d) Carcassonne

Question 11

Question 12

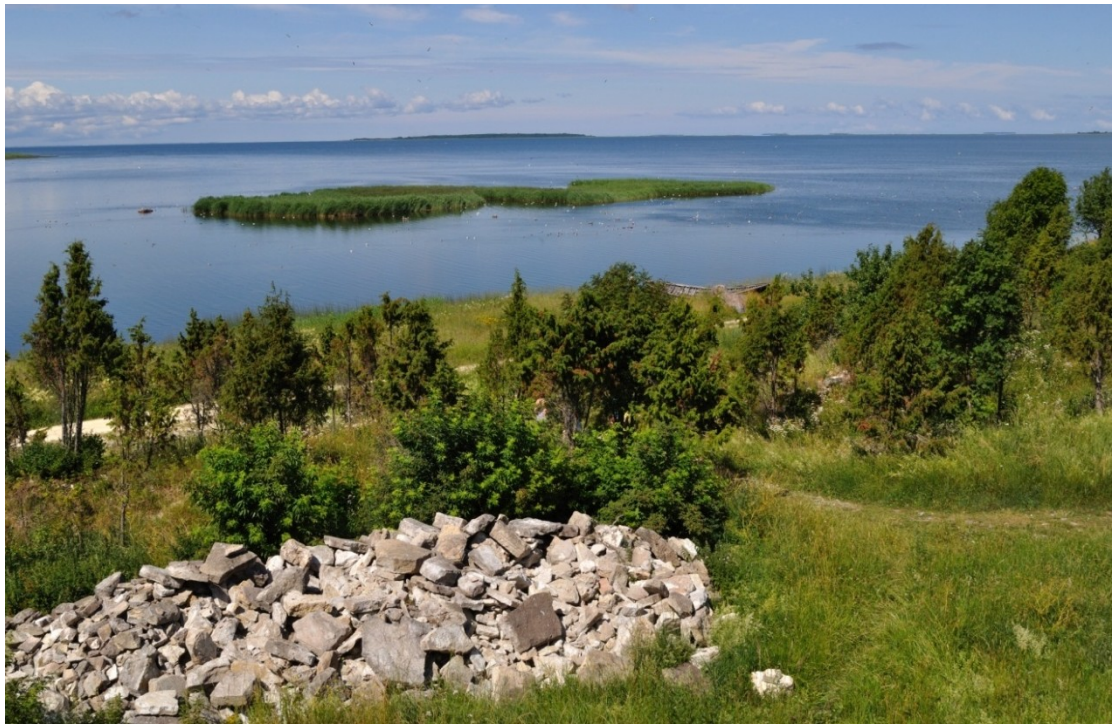

What is the name of the state, where its capital city comprises the smallest share of the total country population?

a) Croatia
b) Poland
c) Czech Republic
d) Slovakia
e) Latvia

Question 13

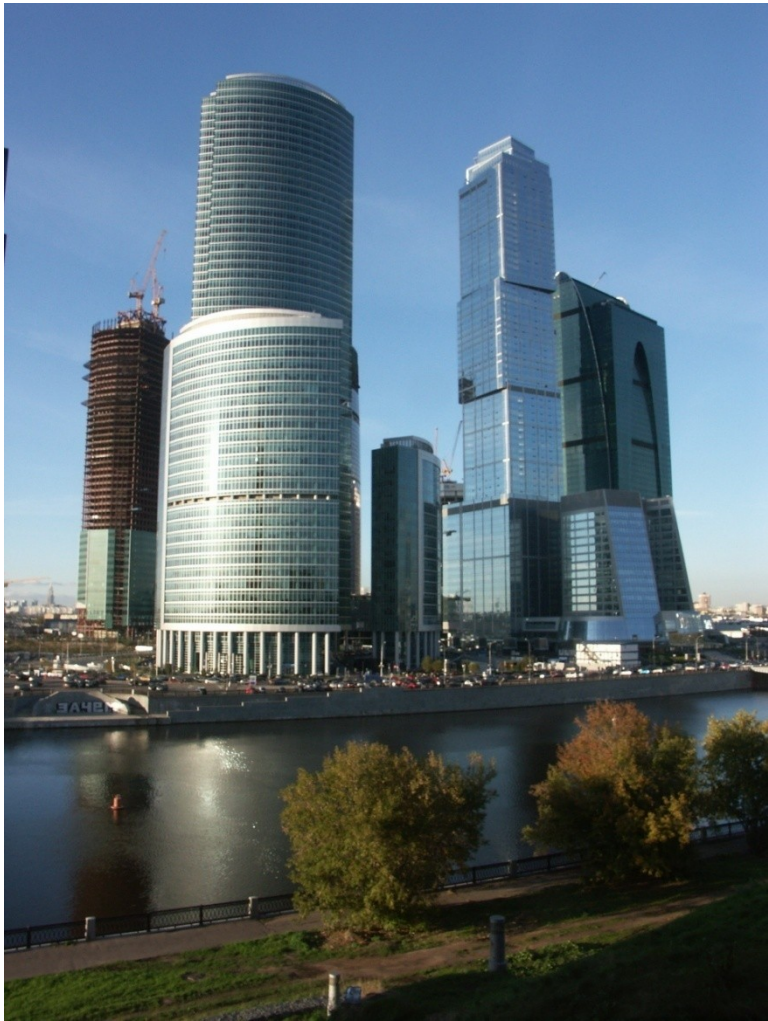

What is the name of the country, where its capital city comprises this biggest share of the country total population?

a) Russia
b) Slovenia
c) Lithuania
d) Estonia
e) Romania

Question 14

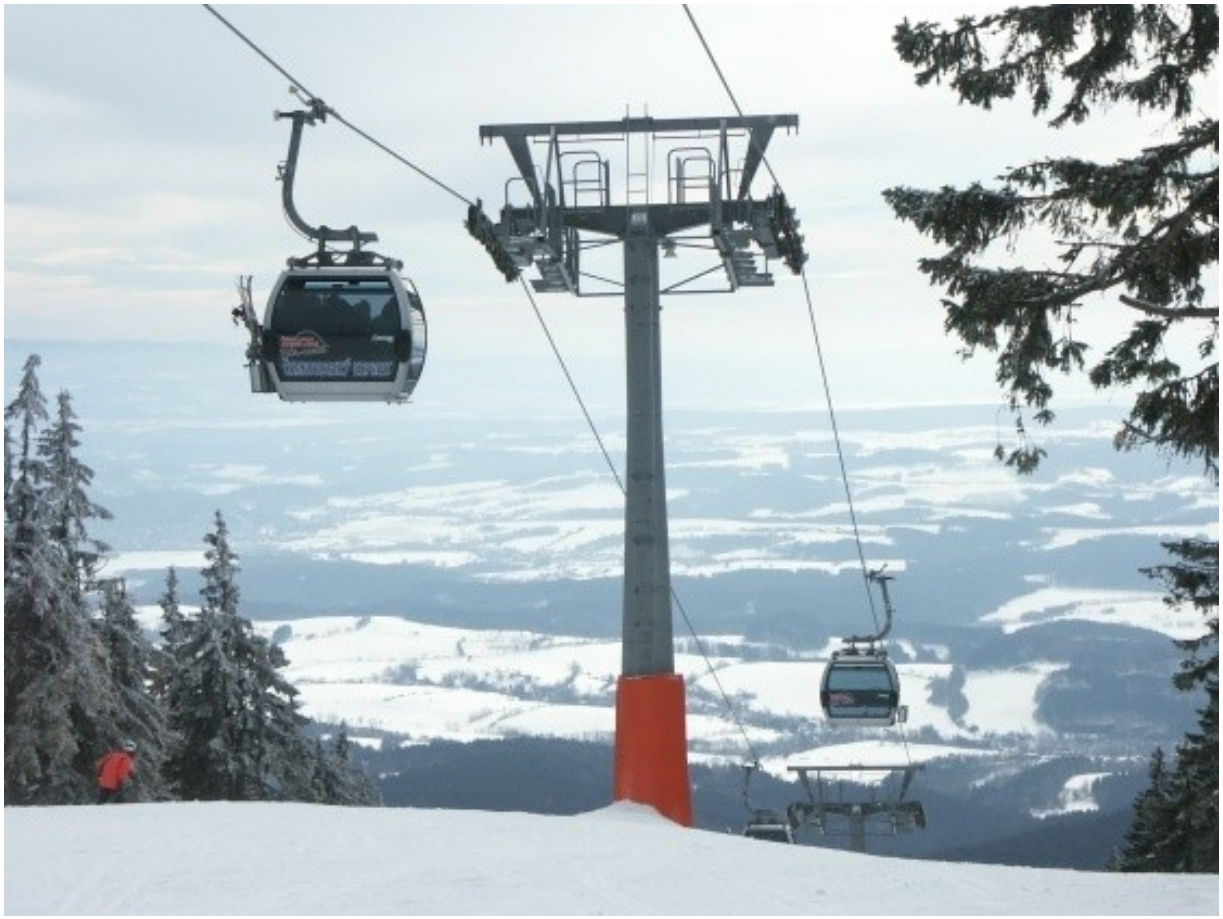

Select the year when the Winter Olympic Games took place max. <u>closely</u> to the Equator?

a) 1998
b) 2000
c) 2002
d) 2004
e) 2006

Question 15

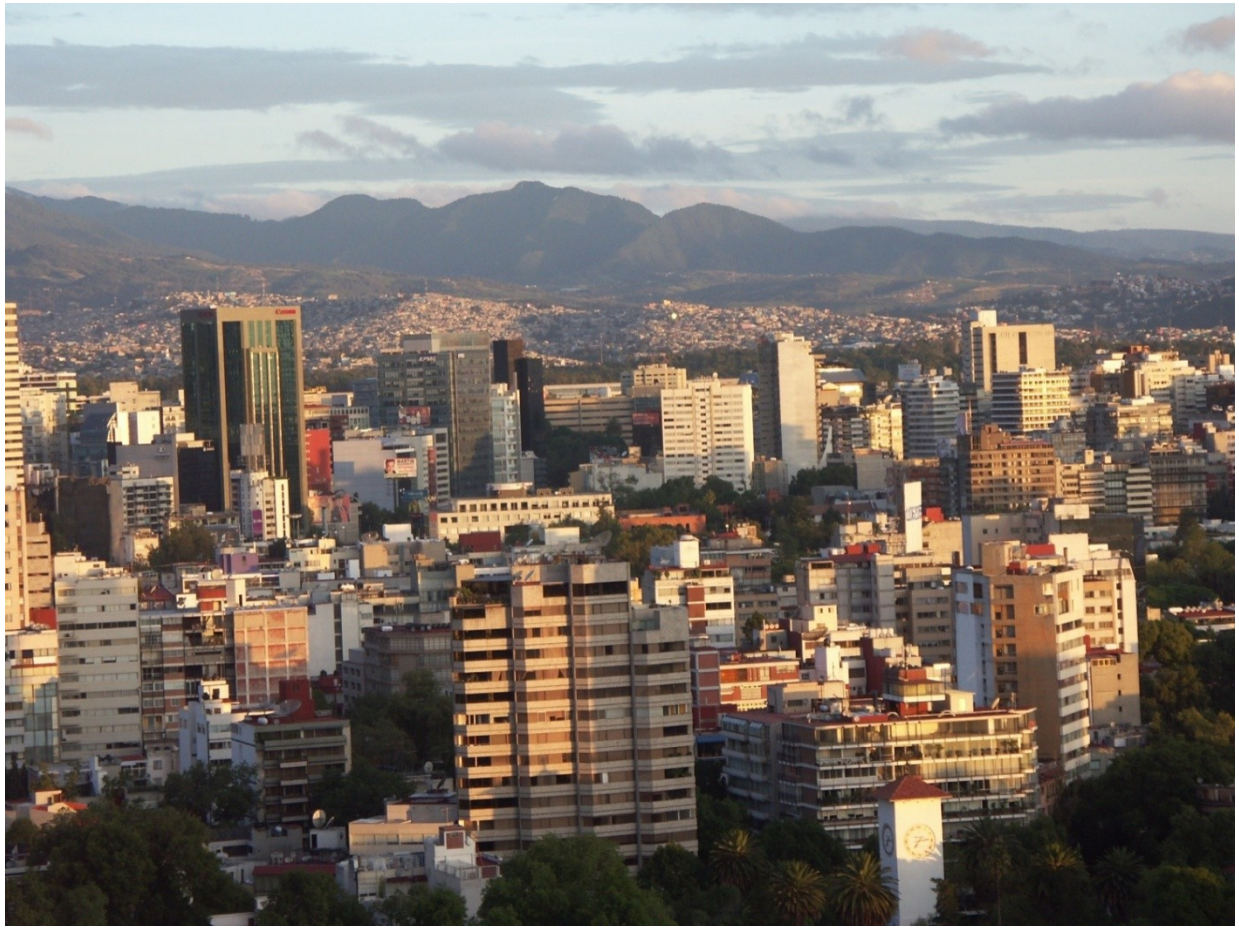

Select the year when the Summer Olympic Games took place in the <u>max. distance</u> from the Equator?

a) 1952
b) 1962
c) 1976
d) 1980
e) 2000

Question 16

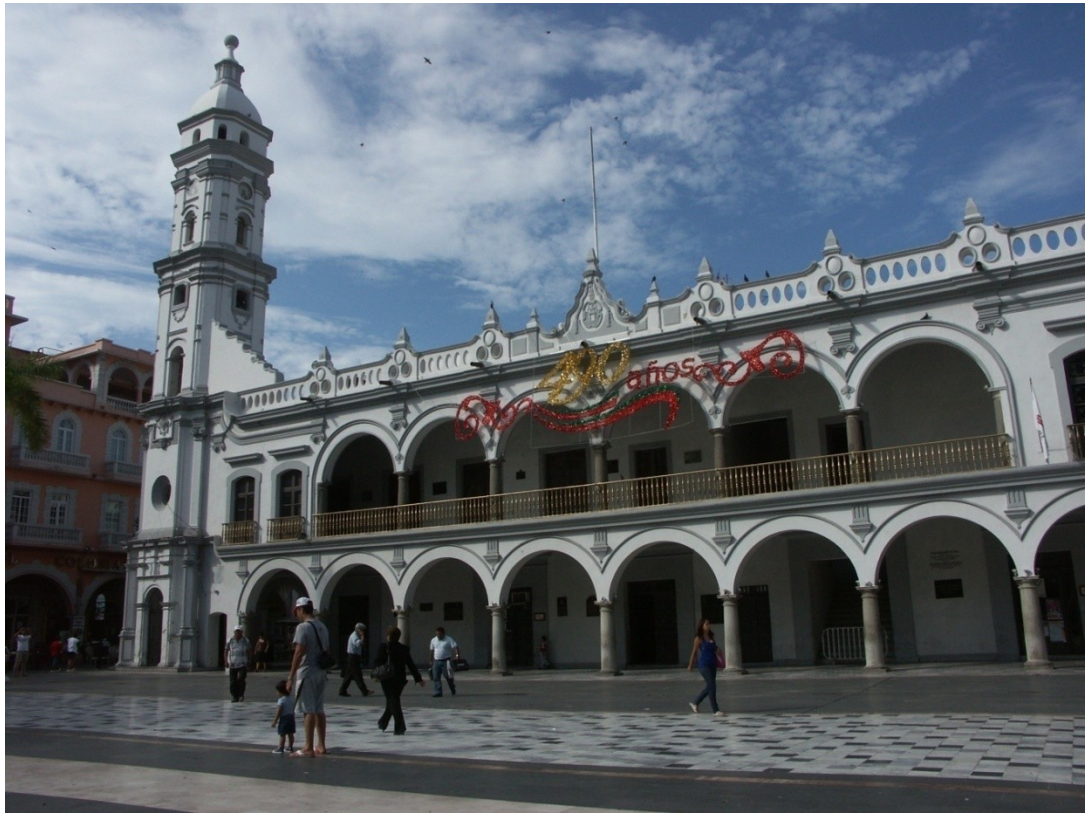

2018 is the actual year. How many times took Summer Olympic Games place on the Southern hemisphere?

a) never
b) once
c) twice
d) three times
e) four times

Question 17

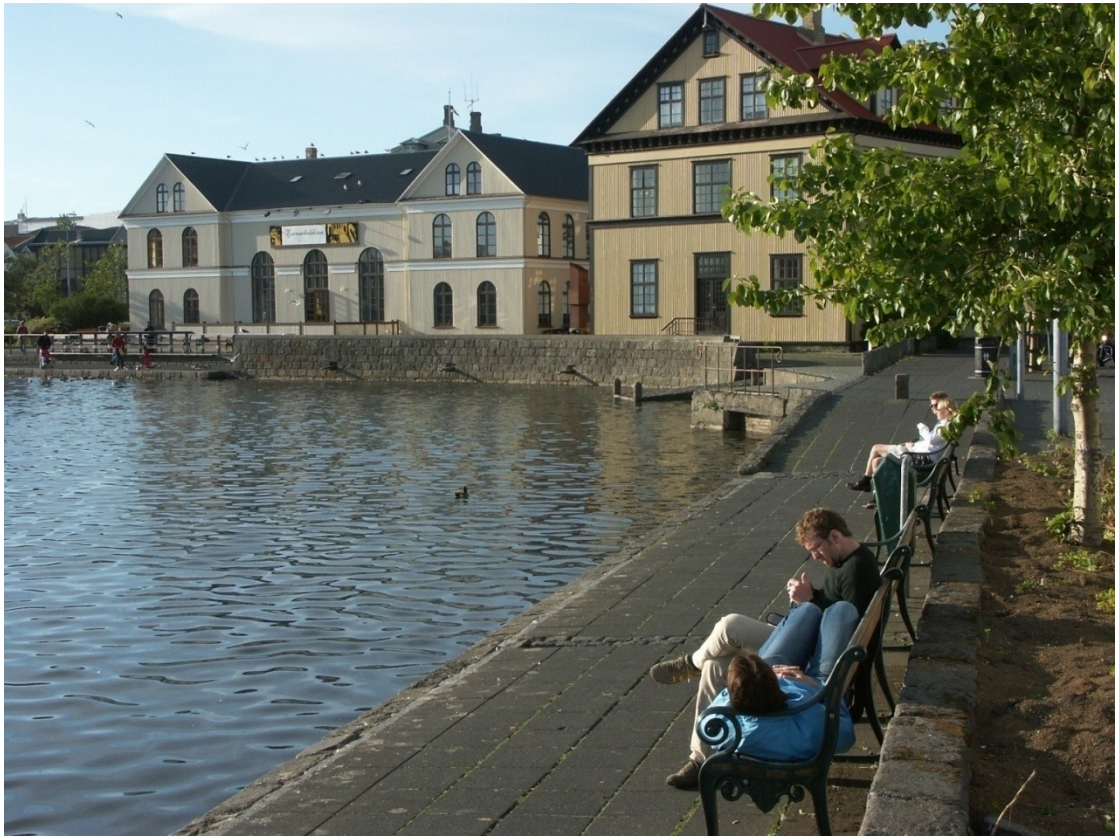

What is an approximate size of the Netherlands?

a) 90 x 90 km
b) 160 x 160 km
c) 200 x 200 km
d) 260 x 260 km
e) 300 x 300 km

Question 18

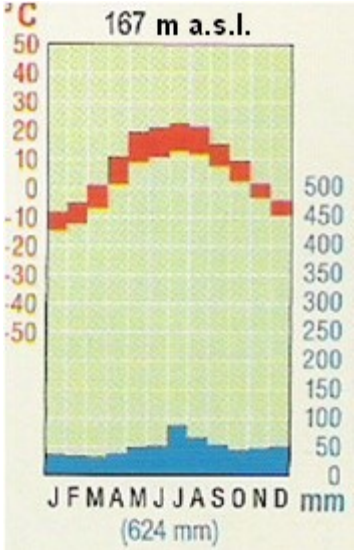

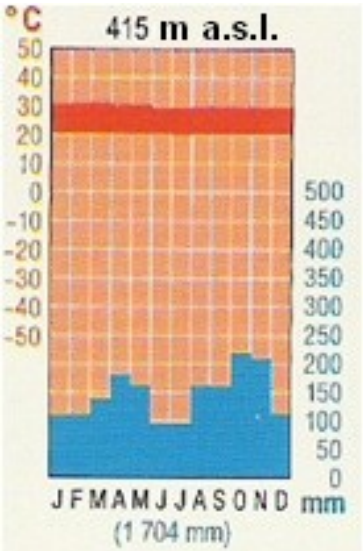

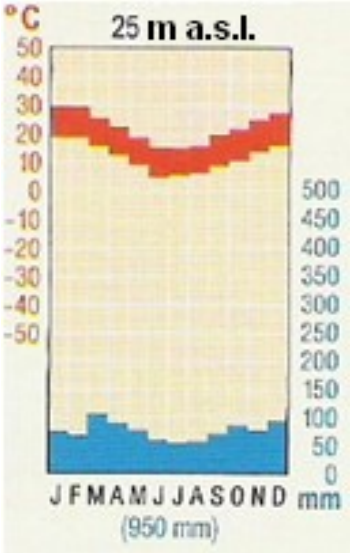

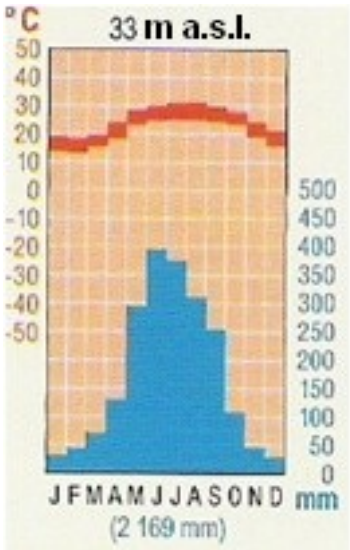

Here are 5 combinations of four cities. Select the right one represented by four annual variations of temperature (°C) and precipitation (mm) below as they are aligned.

a) Buenos Aires, Hongkong, Kisangani, Moskva
b) Moskva, Hongkong, Buenos Aires, Kisangani
c) Moskva, Kisangani, Buenos Aires, Hongkong
d) Kisangani, Hongkong, Buenos Aires, Moskva

Question 19

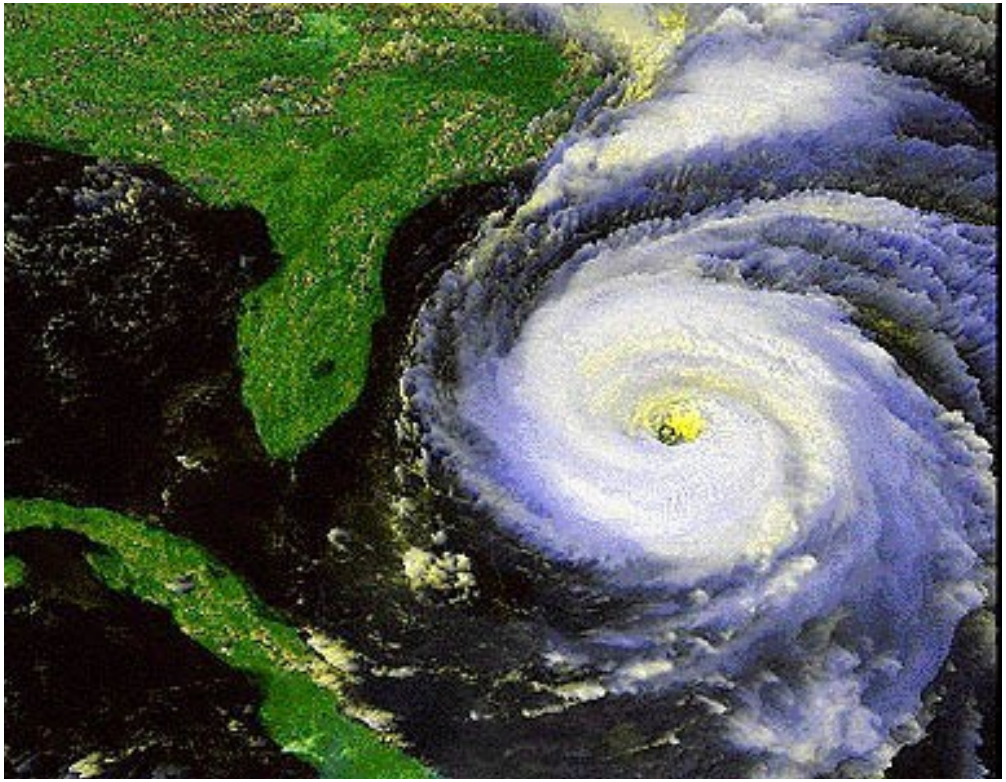

The satellite image of Florida presents:

a) willy-willy
b) hurricane
c) bagyo
d) typhoon

Question 20

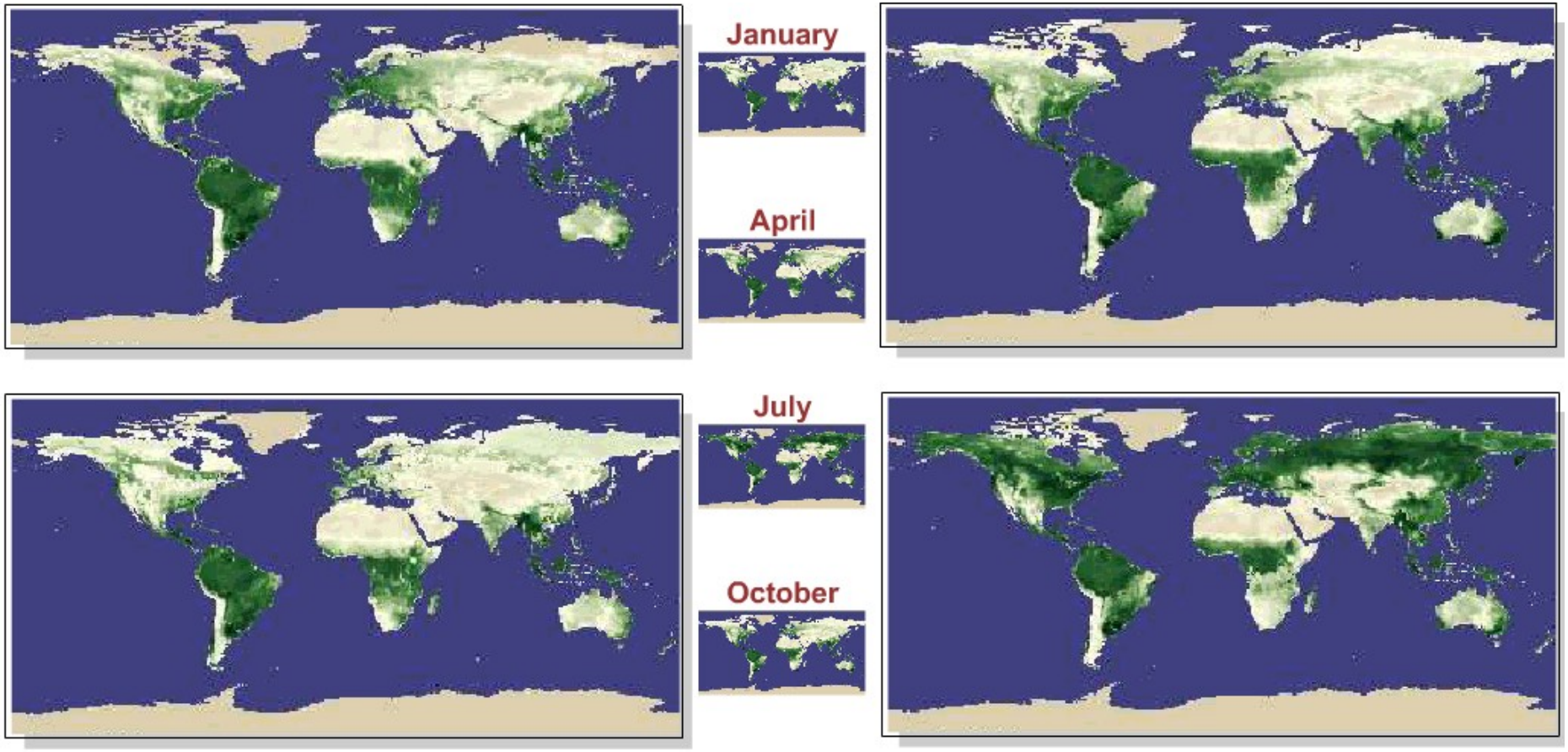

The figures of the World present:

a) population density
b) biomass production
c) average month air temperature by night
d) soil erosion intensity

Question 21

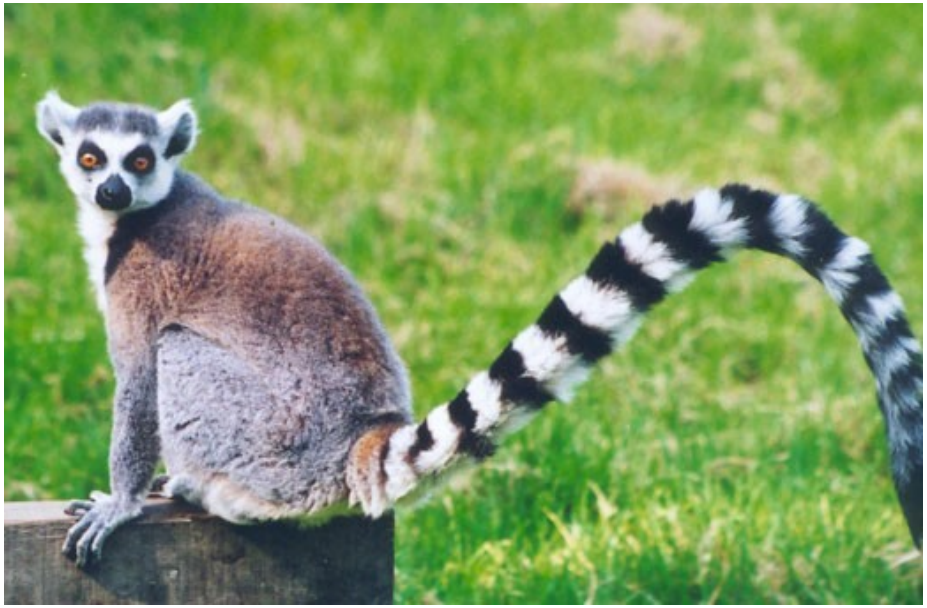

The animal shown on the picture lives mostly in:

a) New Guinea

b) Caribbean Islands

c) Madagascar

d) New Zealand

Question 22

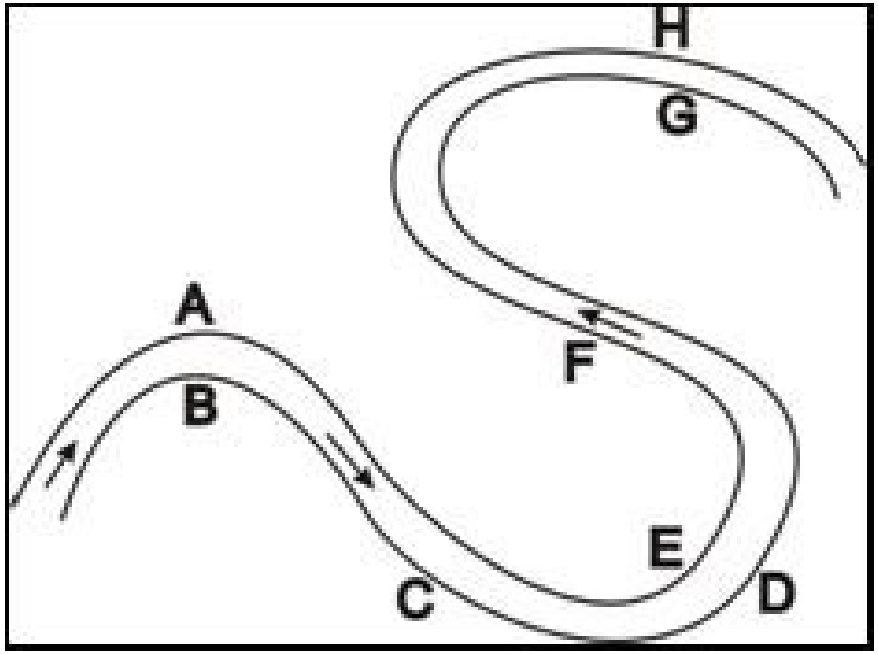

Erosion processes are dominated in the section:

a) A and D, sedimentation processes predominate in the section E
b) B, C and D, sedimentation processes predominate in sections A, E, F
c) G and sedimentation processes predominate in the section H
d) No answer is correct

Question 23

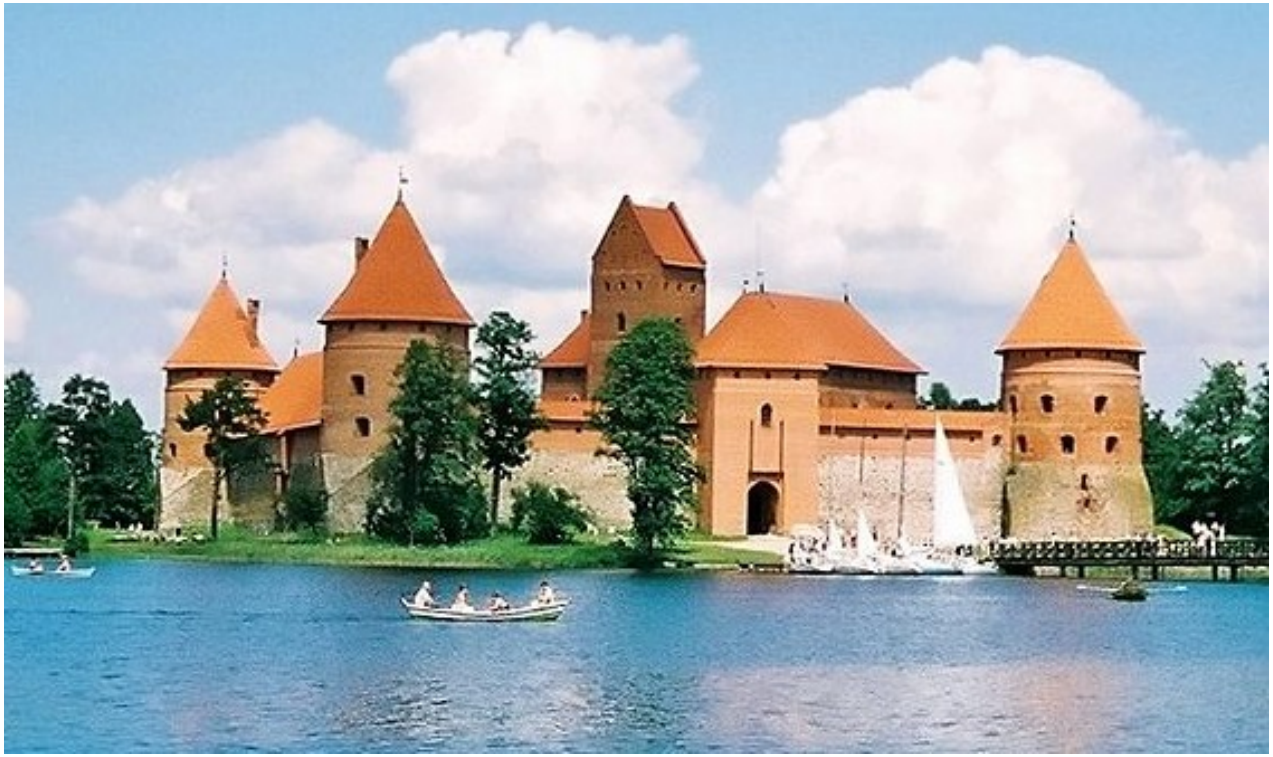

Which state does not border the state whose dominant feature is in the picture?

a) Belarus

b) Poland

c) Estonia

d) Latvia

Question 24

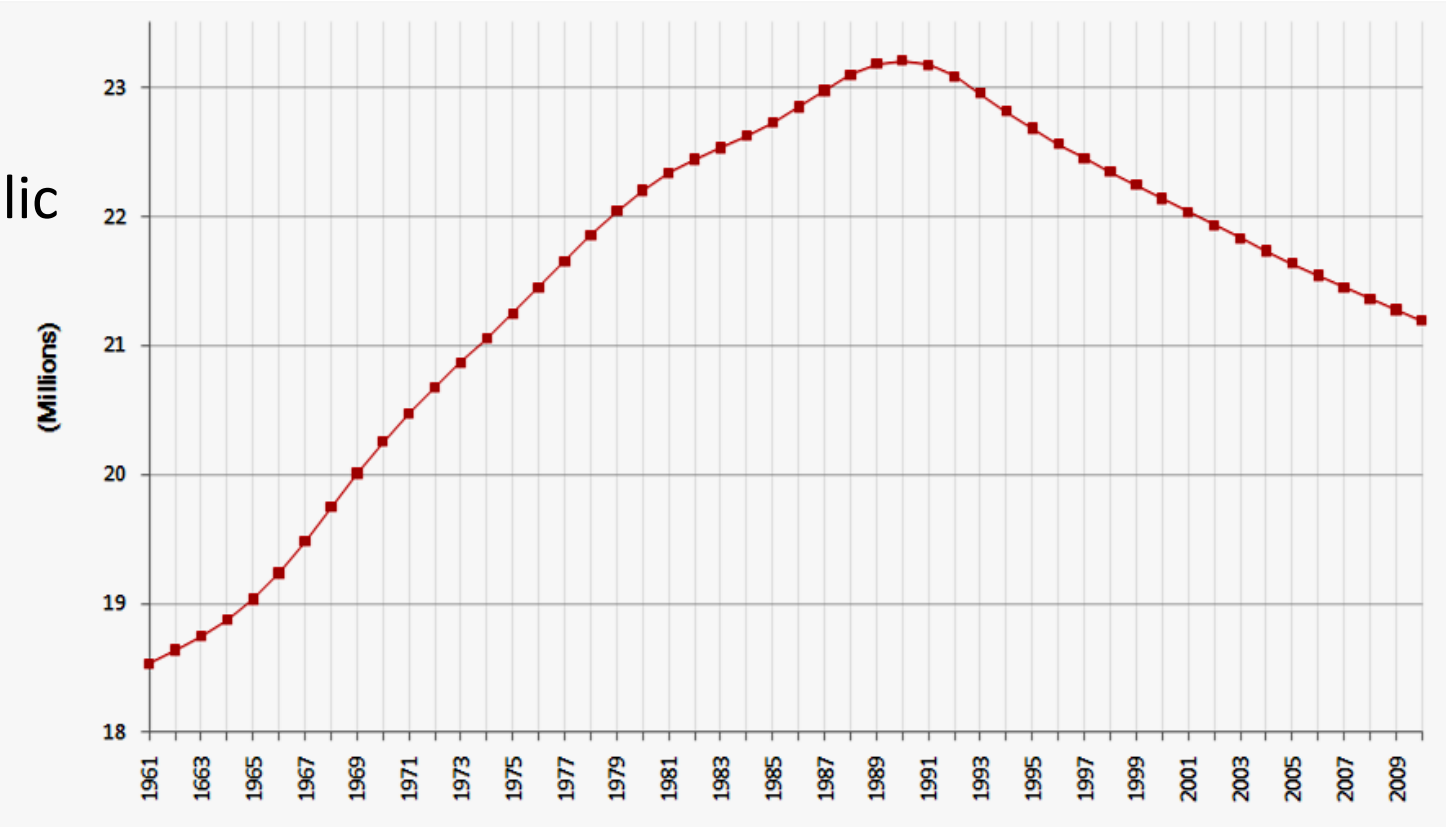

Select a state whose population development in 1961 - 2009 is shown in the graph.

a) Czech Republic

b) Romania

c) Hungary

d) Poland

Question 25

A B C

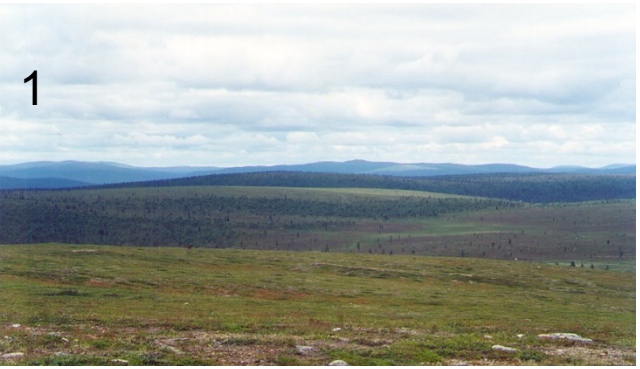

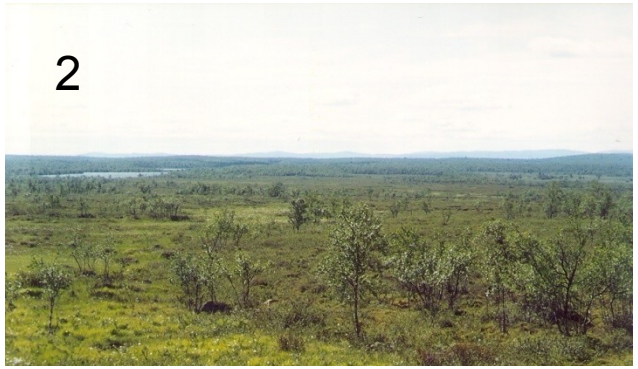

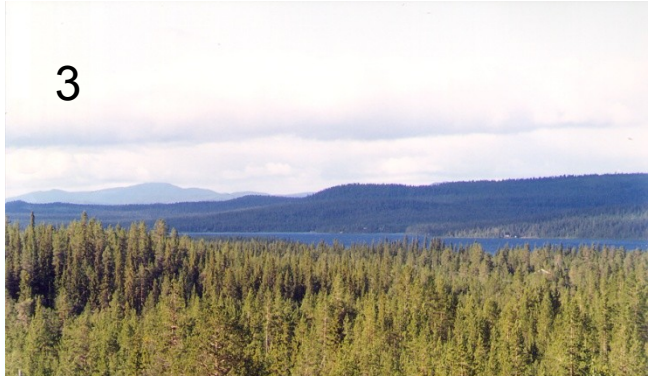

A squirrel B reindeer C lemming

What combination of area color, photography and animal name is correct (from the top to the bottom)?

a) A2C
b) B3A
c) C1A
d) B2B

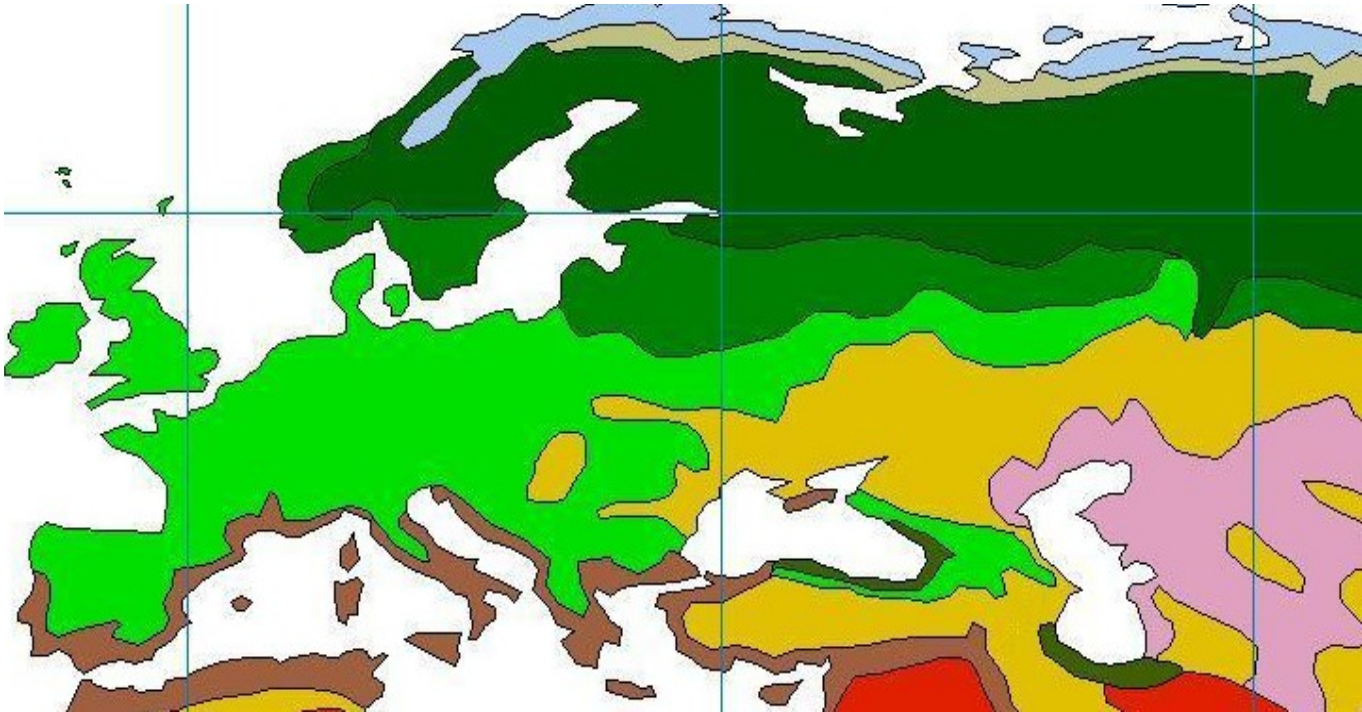

End of the multimedia test

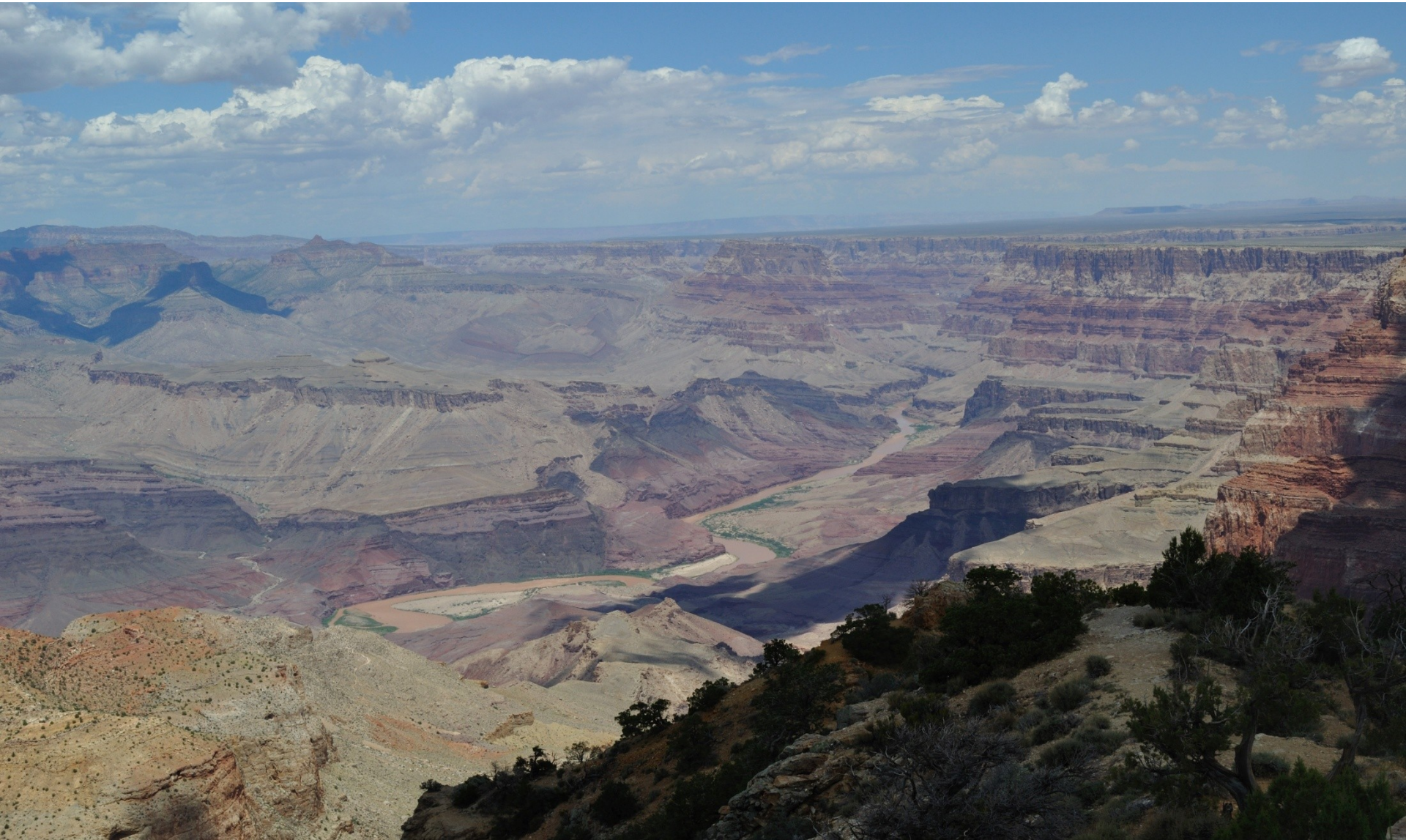