Znázorněte vzdálenost útvarů:

a)

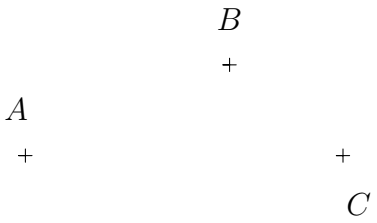

úsečka AB a bod C

b)

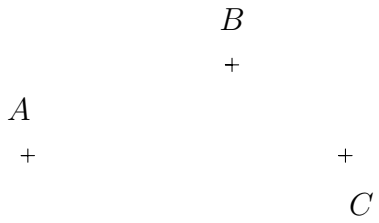

přímka AB a bod C

c)

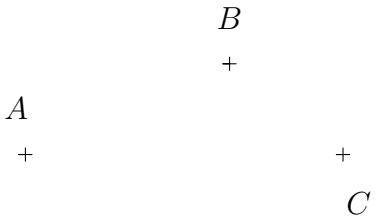

polopřímka AB a bod C

d)

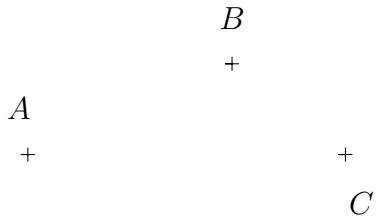

polopřímka BA a bod C

e)

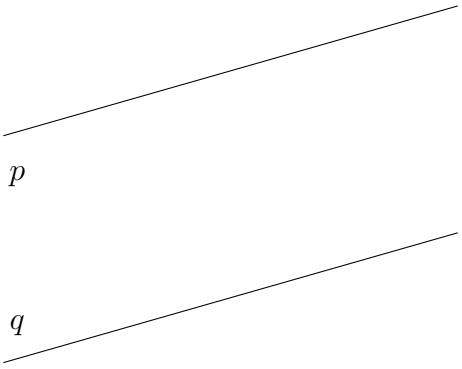

přímky p a q

f)

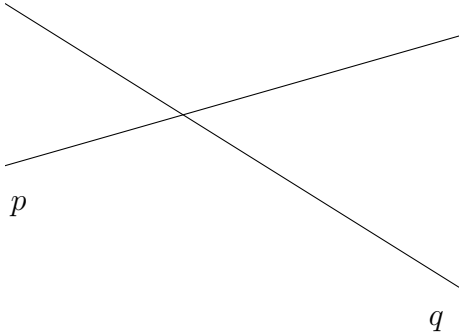

přímky p a q

g)

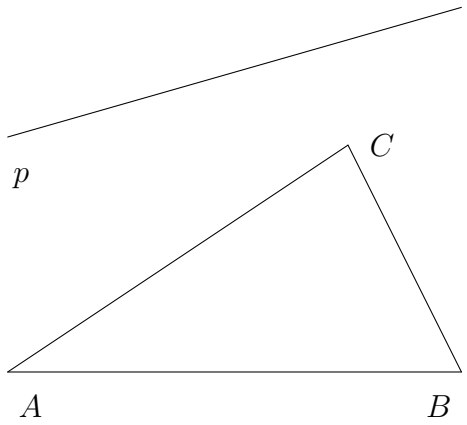

přímka a trojúhelník

h)

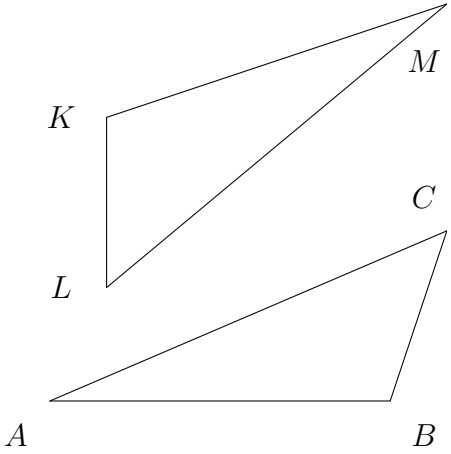

dva trojúhelníky

i) kružnice $k(S, r)$ a kruh $\mathcal{K}(S', r')$

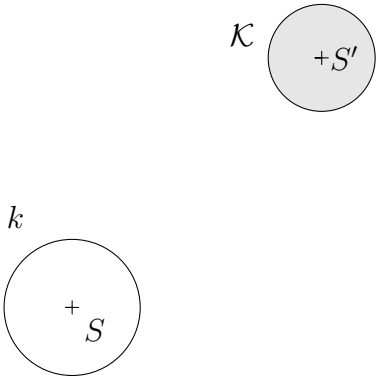

j) kružnice $k(S, r)$ a kruh $\mathcal{K}(S, r')$

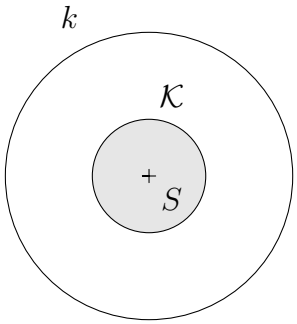