C8953
NMR structural analysis - seminar
Vector model & edited ^{13}C NMR spectra

Jan Novotný
176003@mail.muni.cz

March 13, 2024

Determine percentage of dominant regioisomer in attached ^{1}H spectrum:

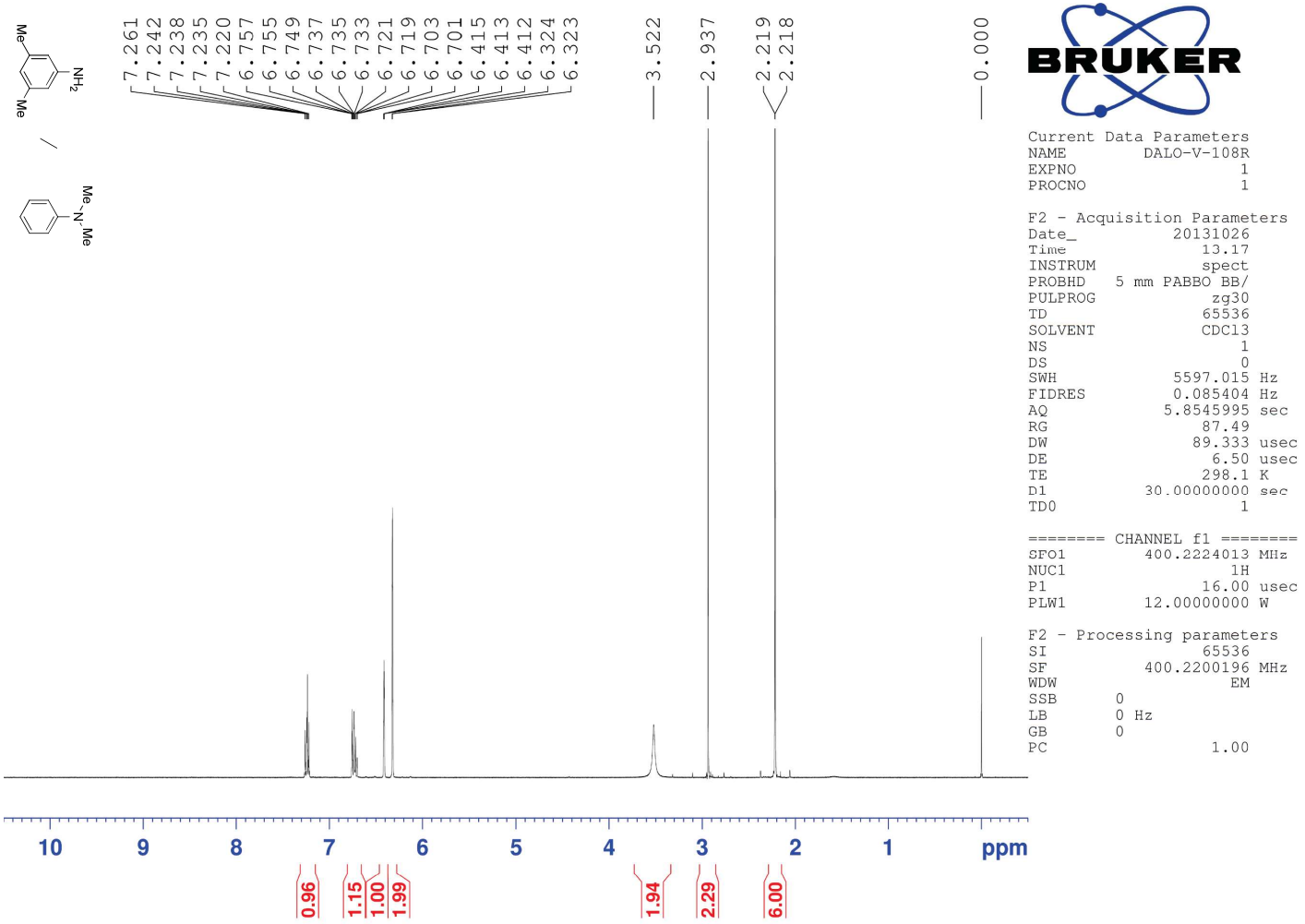

Spectrum S-23: ^{1}H NMR spectrum from Table 3.

Determine percentage of dominant regioisomer in attached ^{1}H spectrum:

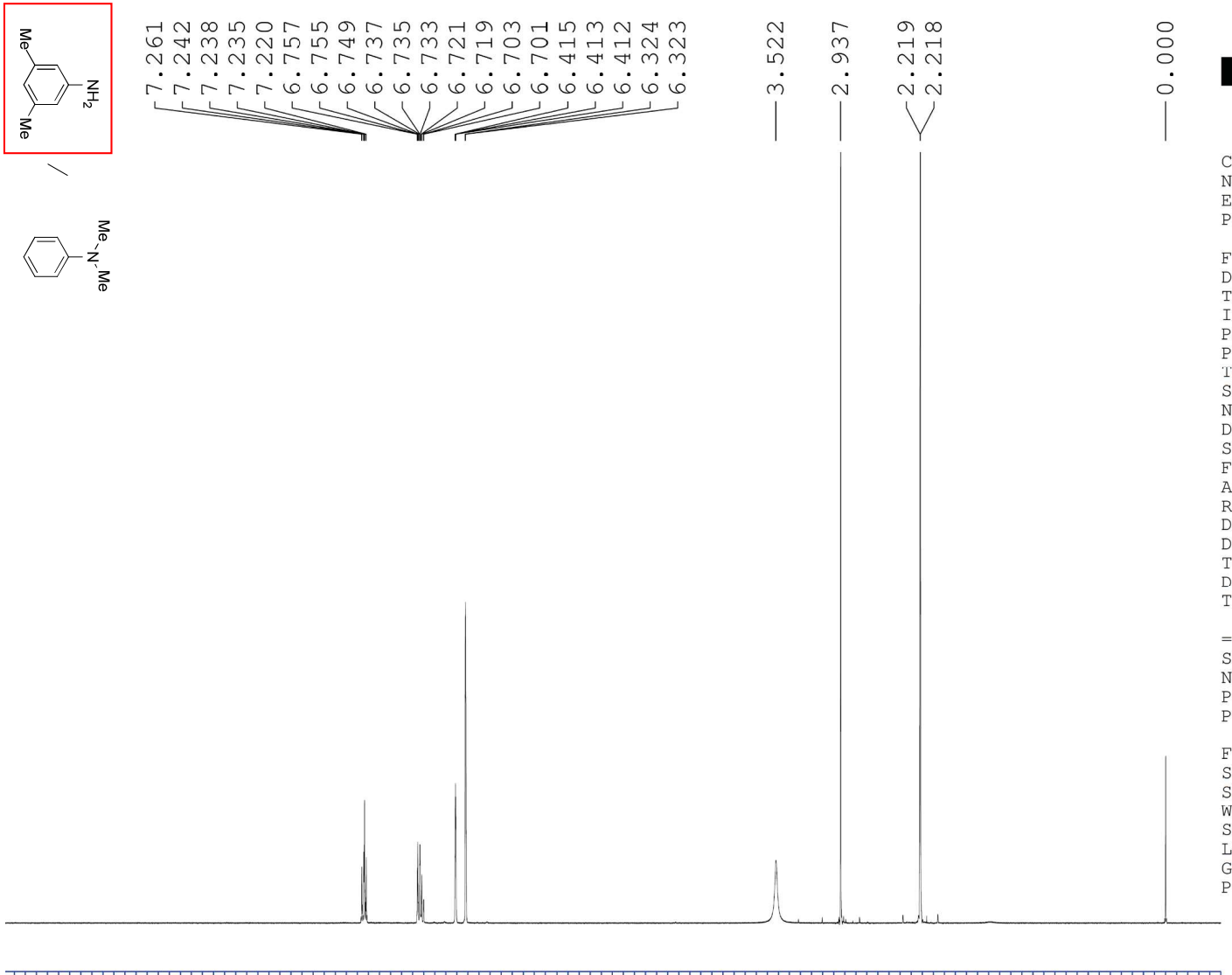

72%

Spectrum S-23: ^{1}H NMR spectrum from Table 3.

Assign correct value of chemical shift to labelled NMR active atoms[1]:

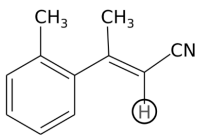

5.22 5.46

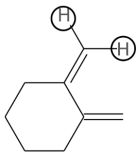

4.64 4.92

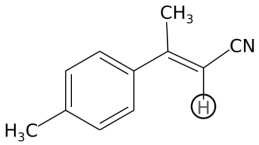

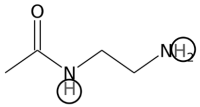

1.5 7.0

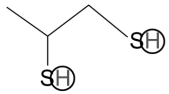

1.65(t) 1.85(d)

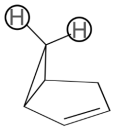

-0.17 0.73

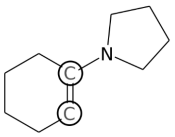

93 142

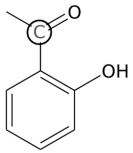

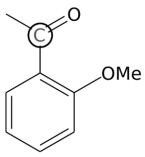

188 197

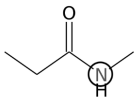

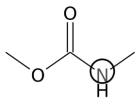

[1] http://www.chem.wisc.edu/areas/reich/chem605/

Assign correct value of chemical shift to labelled NMR active atoms[1]:

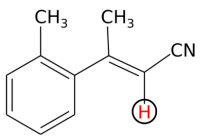

5.22 5.46

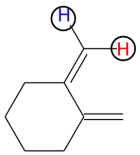

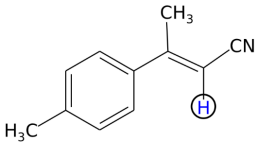

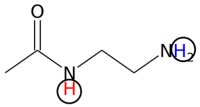

4.64 4.92

1.5 7.0

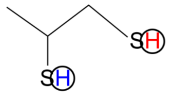

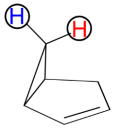

1.65(t) 1.85(d)

-0.17 0.73

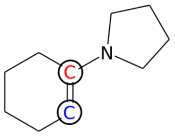

93 142

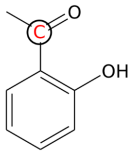

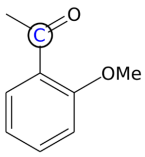

188 197

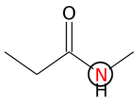

>

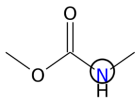

[1] http://www.chem.wisc.edu/areas/reich/chem605/

Diastereotopicity[1] Determine the equivalency of geminal protons

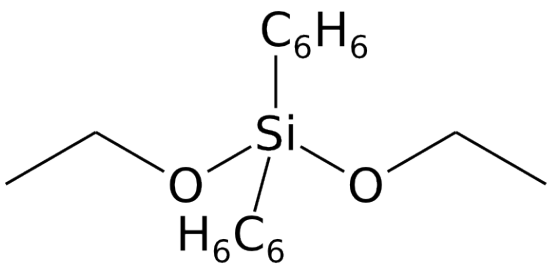

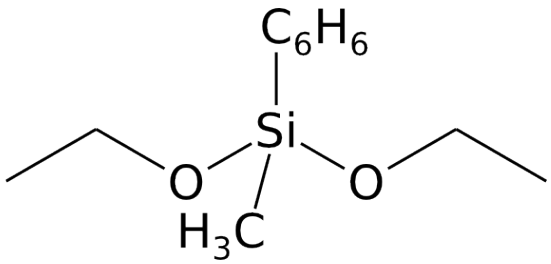

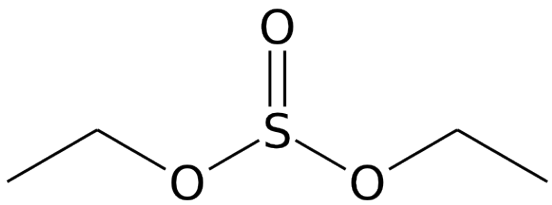

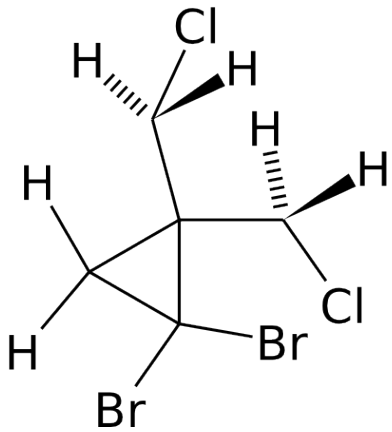

[1] http://www.chem.wisc.edu/areas/reich/chem605/

Diastereotopicity[1] Determine the equivalency of geminal protons

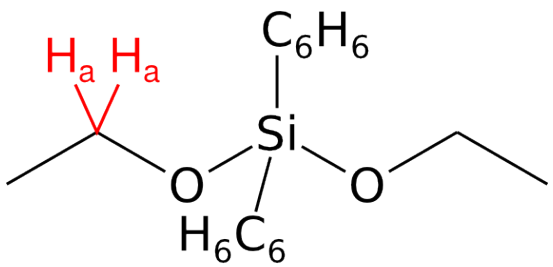

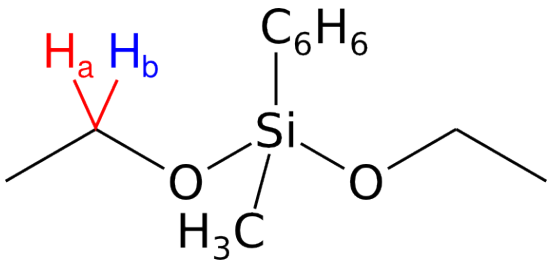

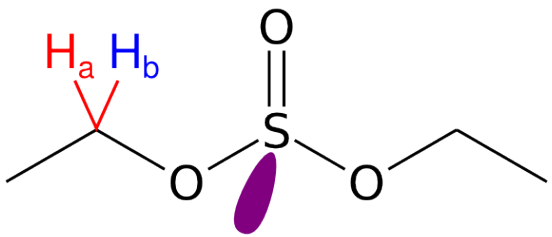

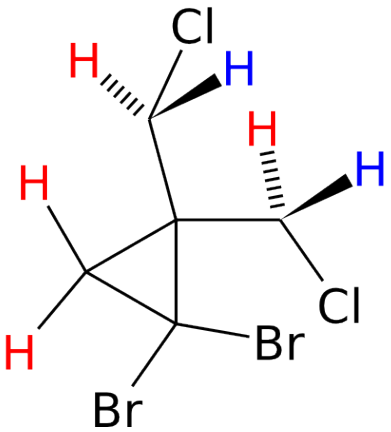

[1] http://www.chem.wisc.edu/areas/reich/chem605/

Values of chemical shift of important solvents

Abbr.	Formula	^{1}H	^{13}C
ACN	CH_3CN	1.9	118
Benzene	C_6H_6	7.2	128
	$CHCl_3$	7.2	77
DCM	CH_2Cl_2	5.3	54
DMF	$(CH_3)_2NCHO$	2.9, 8.0	32, 163
DMSO	$(CH_3)_2SO$	2.5	40
MeOH	CH_3OH	3.3, 4.8	49
Water	H_2O	**4.8**	-

EXPLAIN effect of solvent on the position of residual ^{1}H water signal:

$CHCl_3$ - **1.6**, ACN - **2.1**, DMSO - **3.3**, MeOH - **4.9**

Analysis of simple pulse sequences using vector model

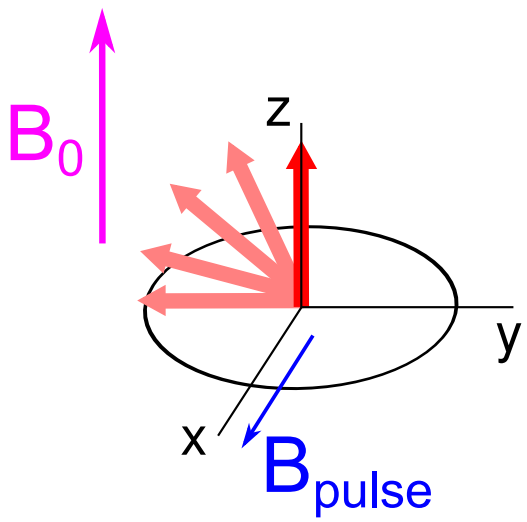

- simple model based on rotation of the vector of bulk magnetization in the plane perpendicular to the vector of magnetic field, direction is determined by the "right-hand rule"
- NMR signal is detectable only as coherent magnetization oscillating in *xy* plane
- the free precession ω (due to the B_0) of magnetization vector is eliminated by introducing rotating frame $\omega_0 \Rightarrow$ magnetic field of excitation pulses (B_1) is motionless and the individual resonance frequencies differs in so called offset $\Omega_i = \omega_i - \omega_0$
- applicability of vector model is rather limited to simple single-quantum experiments without transfer of polarisation

T_1 relaxation

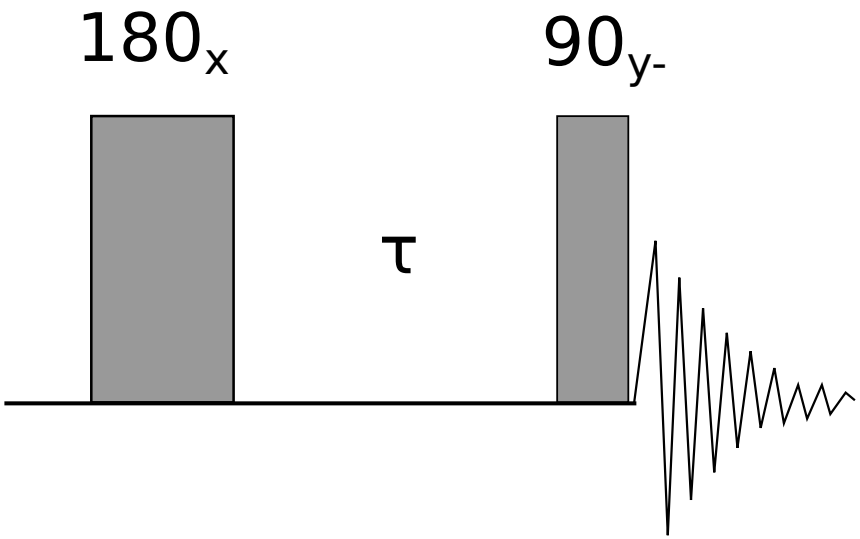

Apply following sequence (inversion recovery) to isolated spin characterized by **a)** $\tau = 2 * T_1$ and **b)** $\tau = 0.2 * T_1$. Draw semi-quantitatively resulting spectrum.

T_1 relaxation

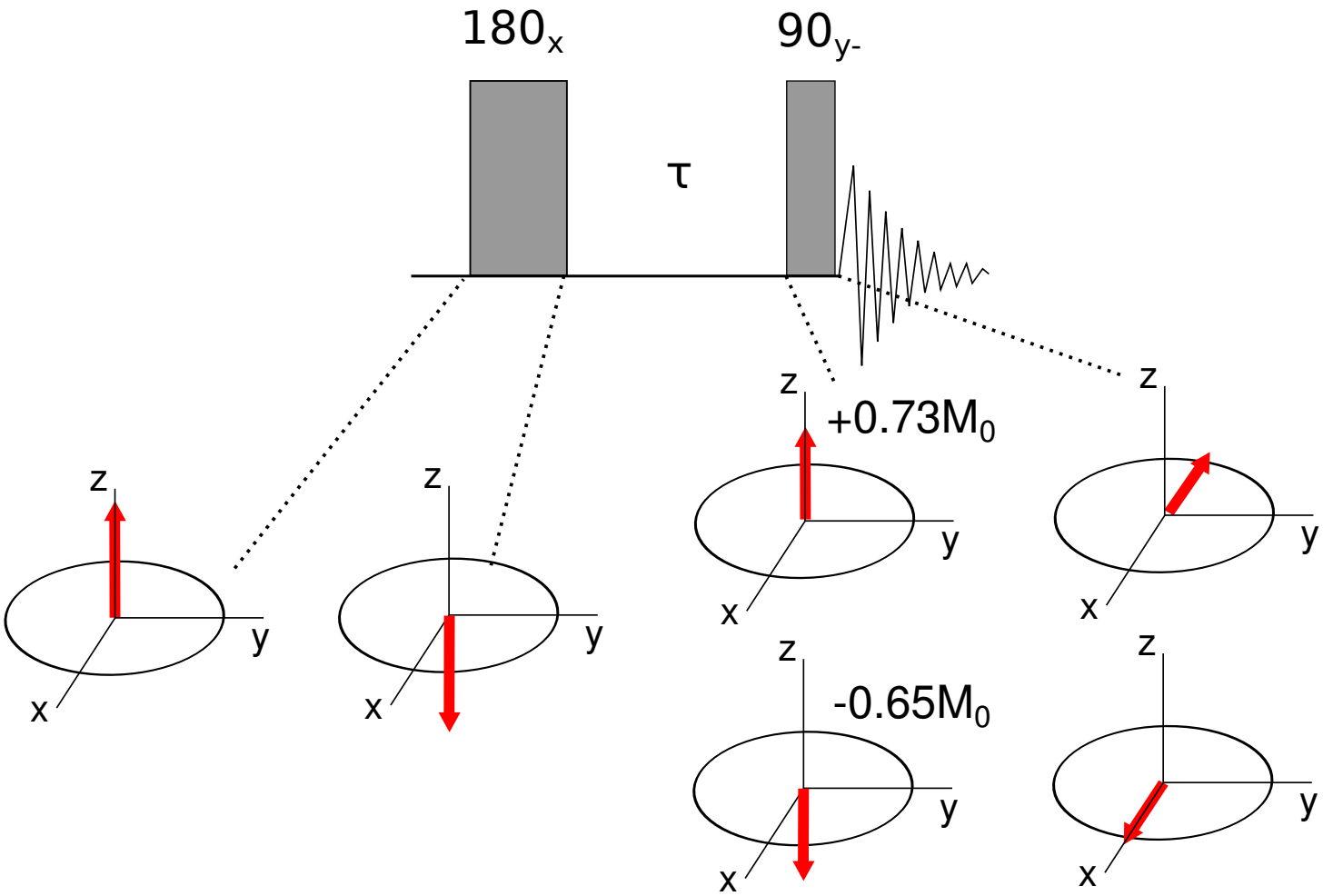

Apply following sequence (inversion recovery) to isolated spin characterized by **a)** $\tau = 2 * T_1$ and **b)** $\tau = 0.2 * T_1$. Draw semi-quantitatively resulting spectrum.

Processing simulated NMR signal:

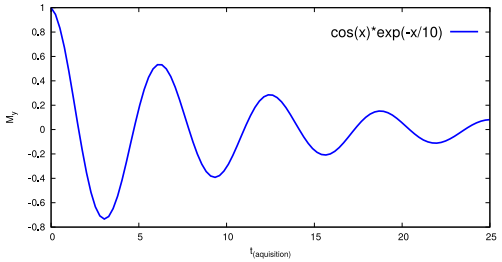

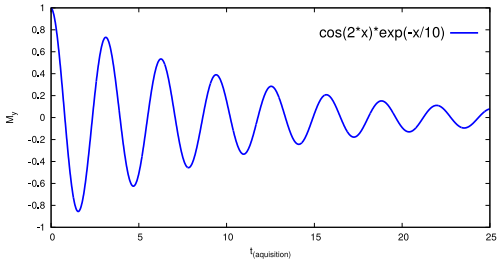

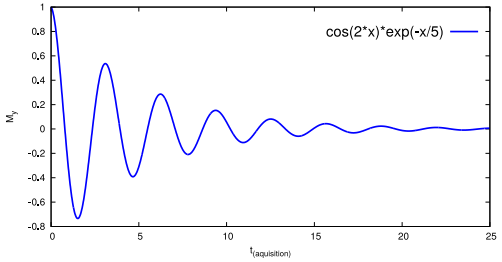

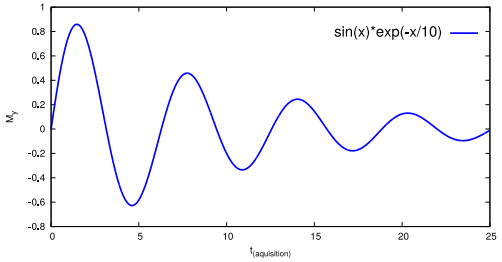

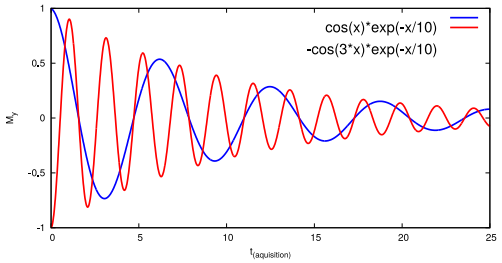

Processing simulated NMR signal:

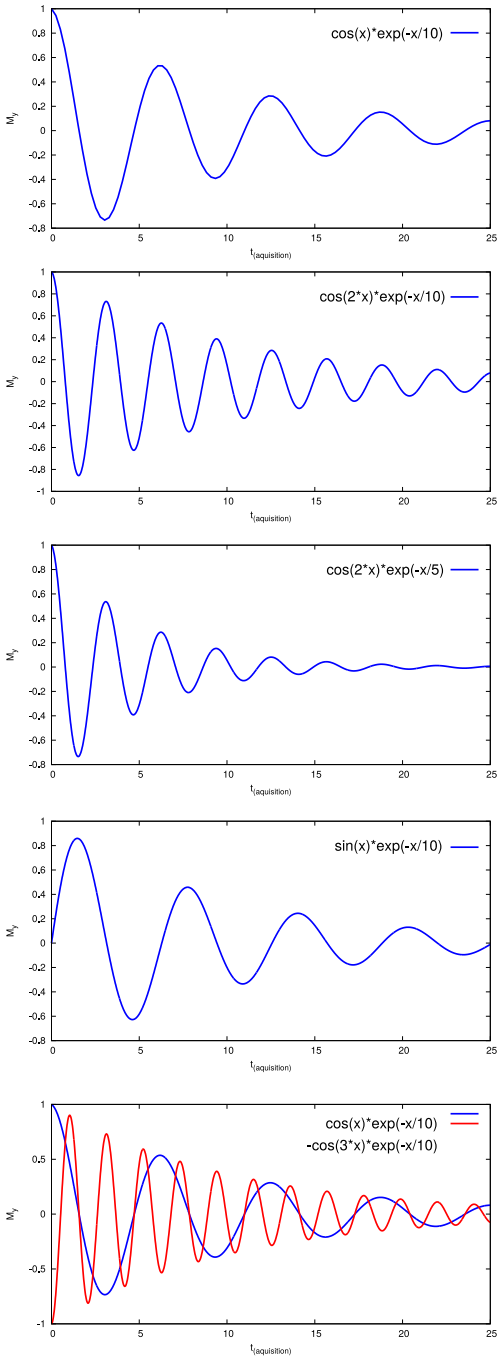

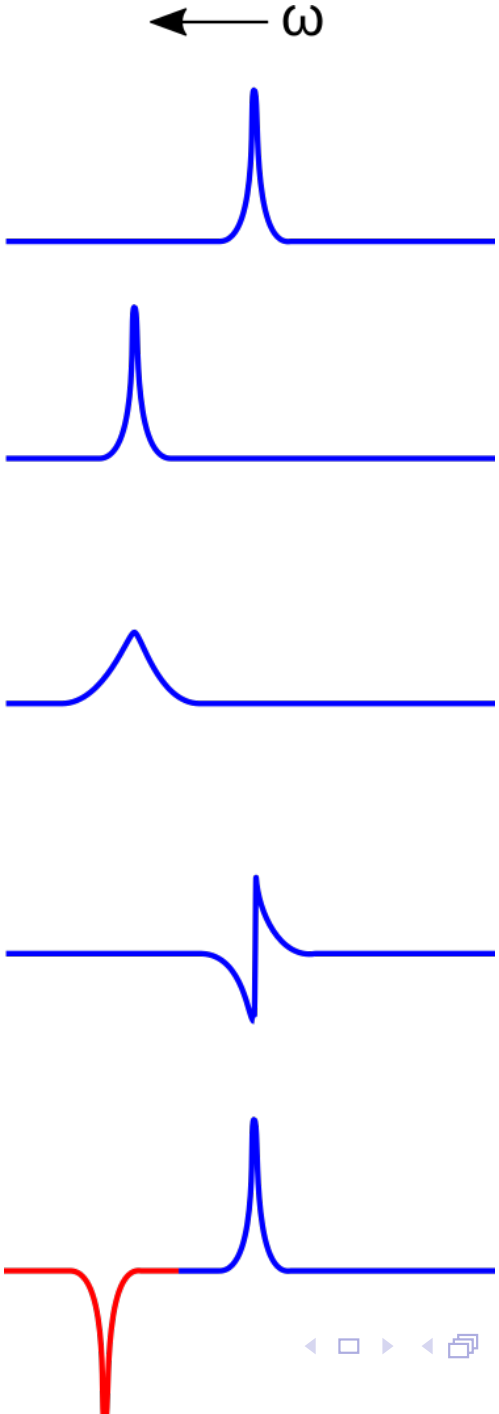

1-

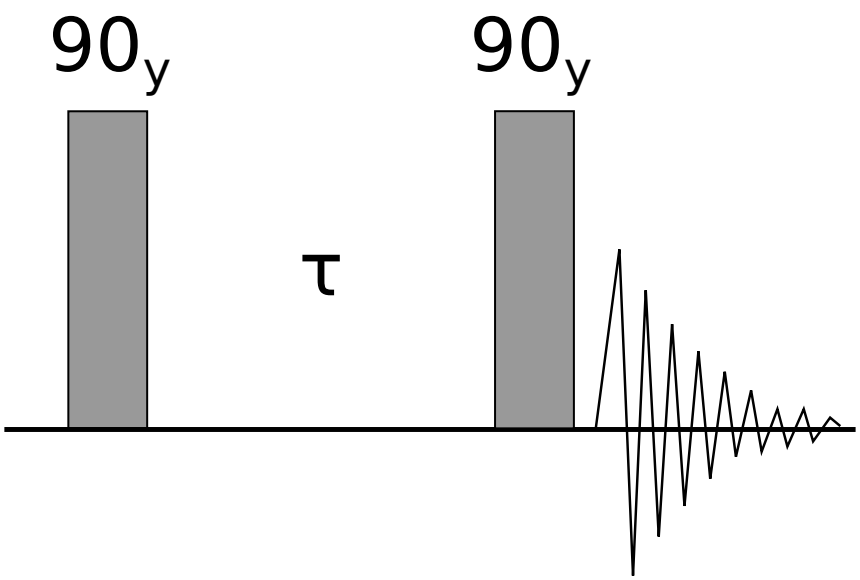

$\bar{1}$ sequence

Draw the evolution of macroscopic magnetization through the sequence:
90(y) - τ - 90(y) - aq
Consider the evolution of an isolated spin due to the chemical shift.

1. How does the result differ for the following offsets: $\Omega\tau = 0, \pi/2, \pi$.
2. Draw lineshapes of resulting signal assuming the a) $y+$ b) $x+$ corresponds to zero phase of receiver (prior phase correction).

1-

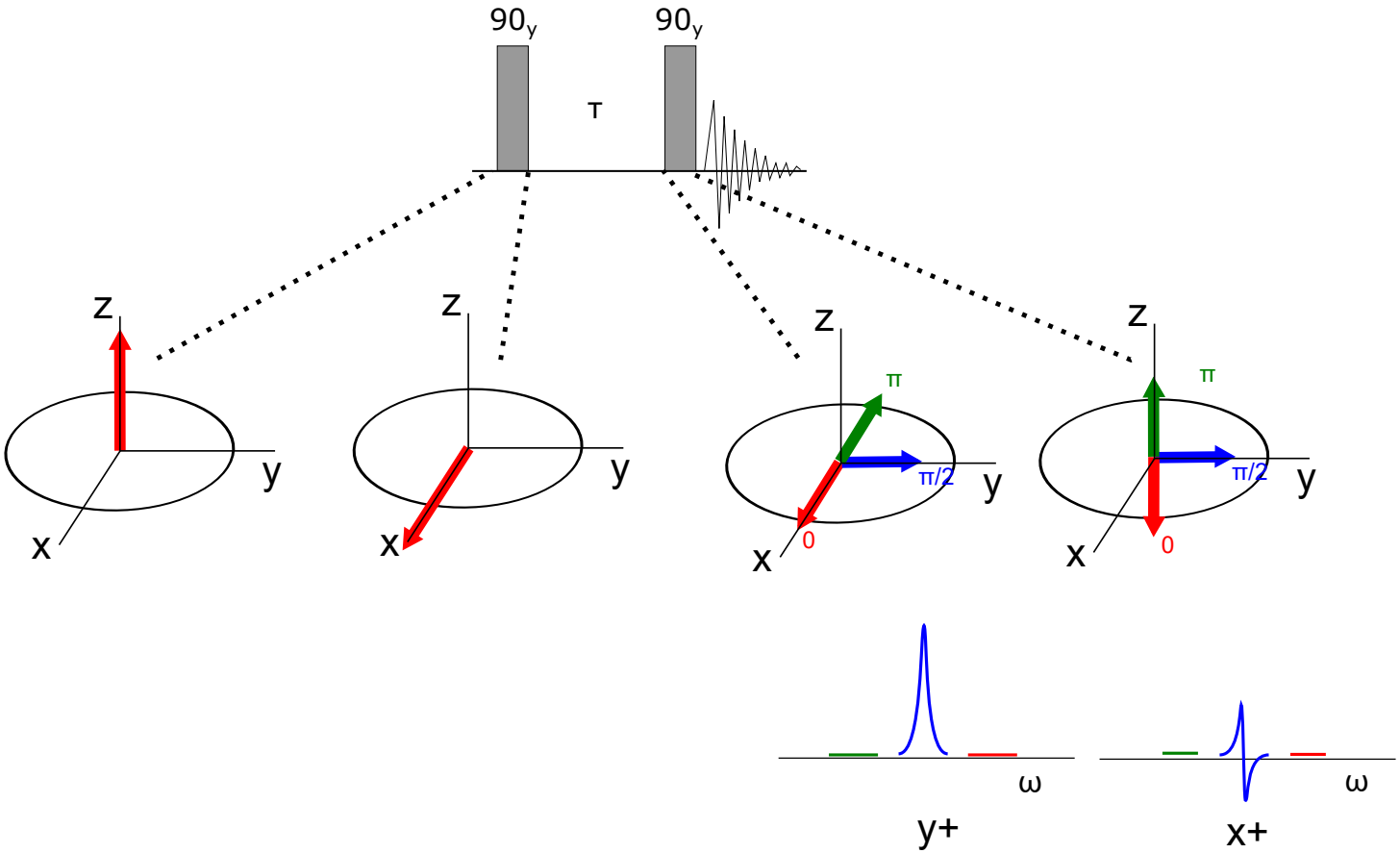

$\bar{1}$ sequence

Draw the evolution of macroscopic magnetization through the sequence:
90(y) - τ - 90(y) - aq
Consider the evolution of an isolated spin due to the chemical shift.

1. How does the result differ for the following offsets: $\Omega\tau = 0, \pi/2, \pi$.
2. Draw lineshapes of resulting signal assuming the a) $y+$ b) $x+$ corresponds to zero phase of receiver (prior phase correction).

Heteronuclear spin echo

By using vector diagrams determine the result of attached pulse sequence.

1. **Ignore 180 pulse** in hydrogen channel for isolated spin systems **a)** ^{13}C-^{1}H and **b)** ^{13}C-$^{1}H_2$. Explain the role of CPD block.
2.

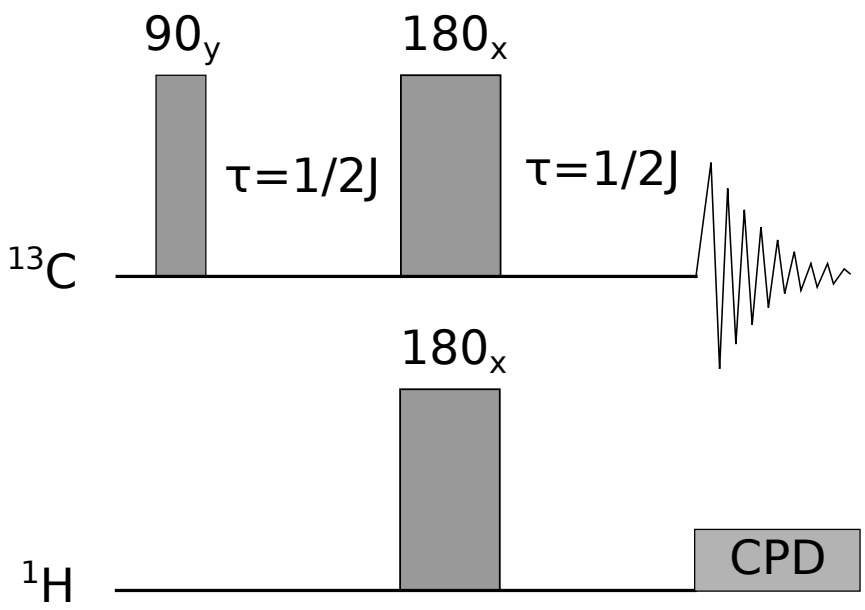

Lets consider **the complete sequence** and isolated spin systems **a)** ^{13}C-^{1}H and **b)** ^{13}C-$^{1}H_2$.

Heteronuclear spin echo

By using vector diagrams determine the result of attached pulse sequence.

1.

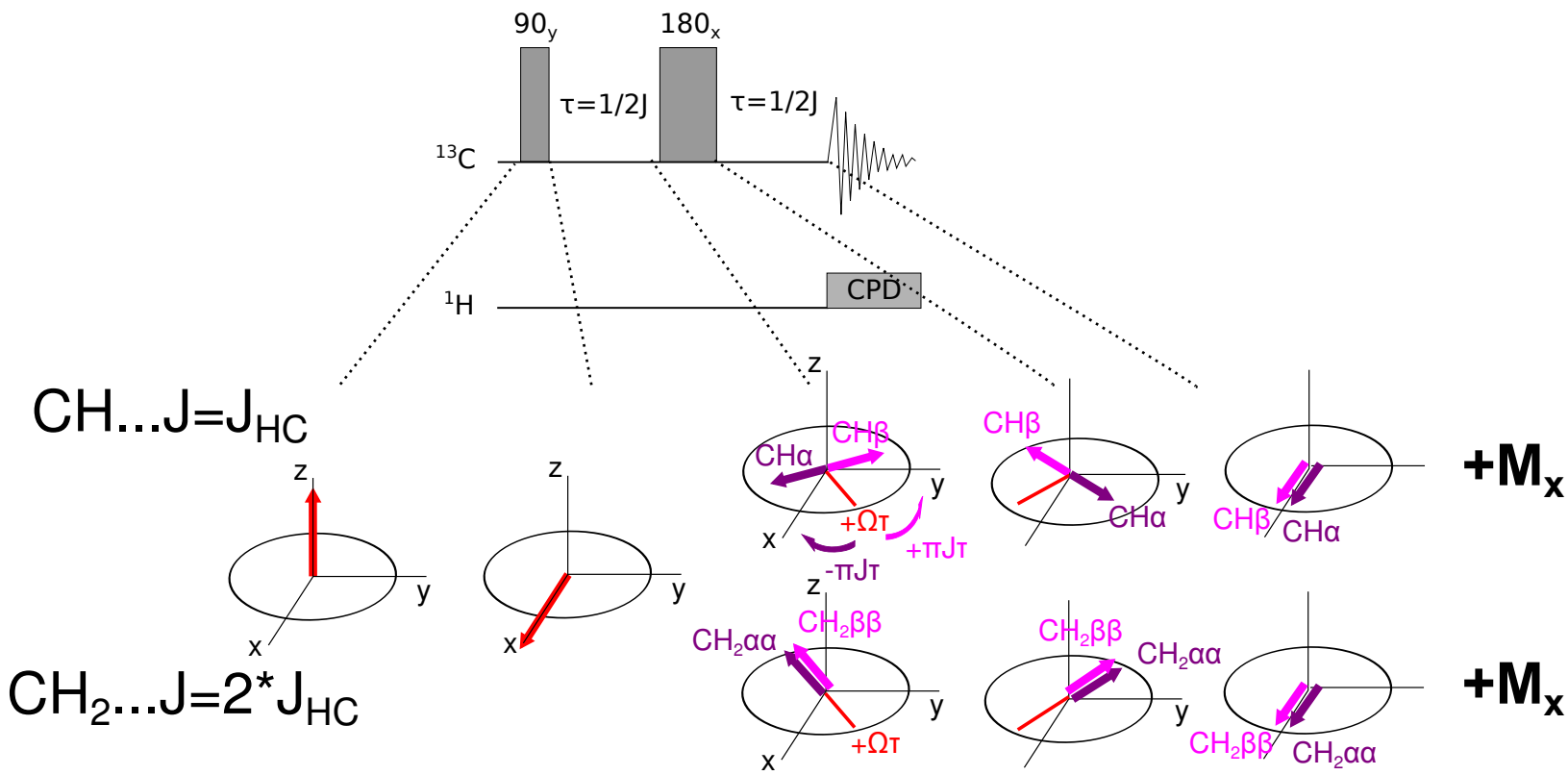

Ignore 180 pulse in hydrogen channel for isolated spin systems **a)** ^{13}C-^{1}H and **b)** ^{13}C-$^{1}H_2$. Explain the role of CPD block.

Heteronuclear spin echo

By using vector diagrams determine the result of attached pulse sequence.

2.

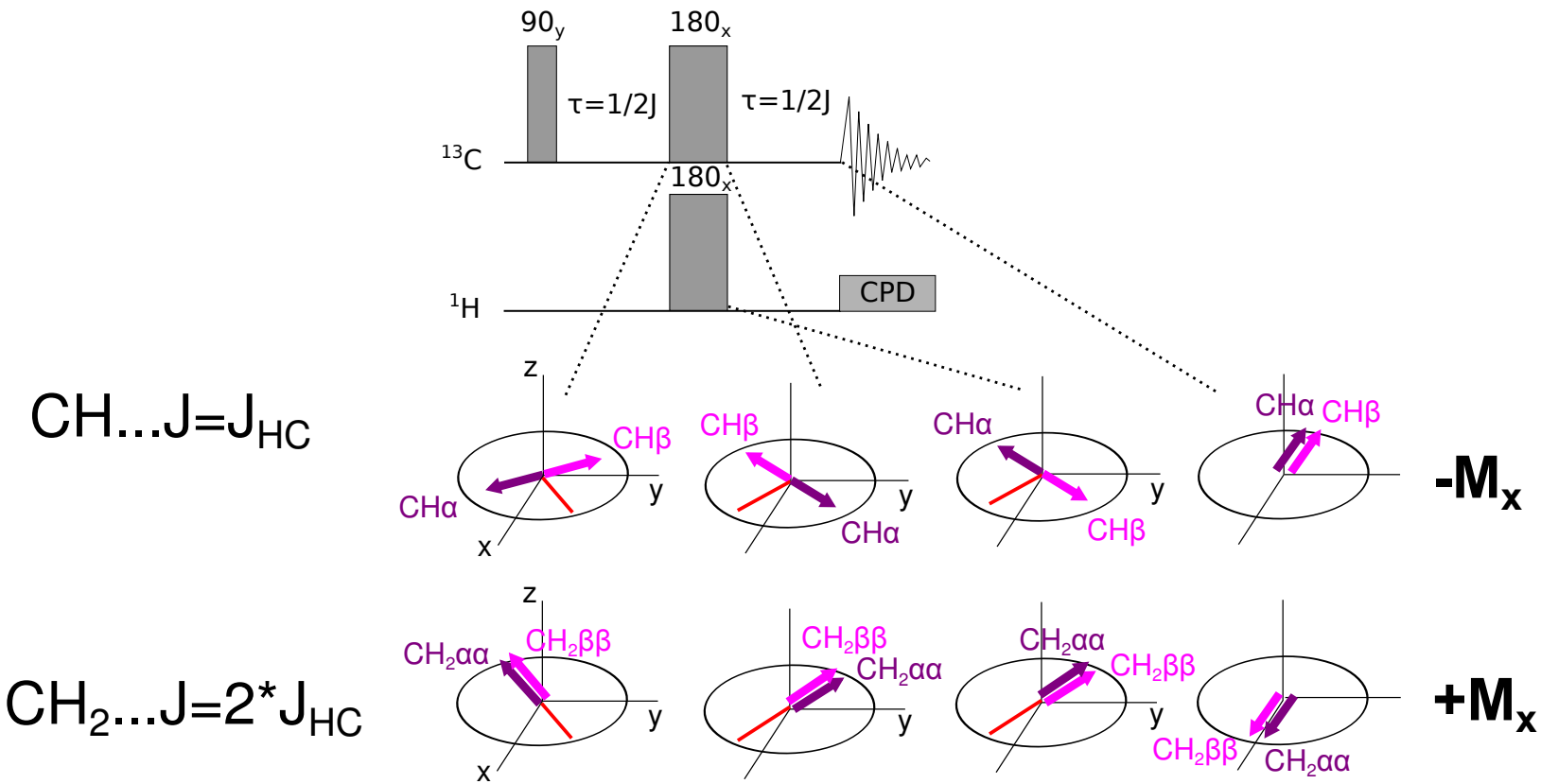

Lets consider **the complete sequence** and isolated spin systems **a)** ^{13}C-^{1}H and **b)** ^{13}C-$^{1}H_2$.

APT - Attached Proton Test

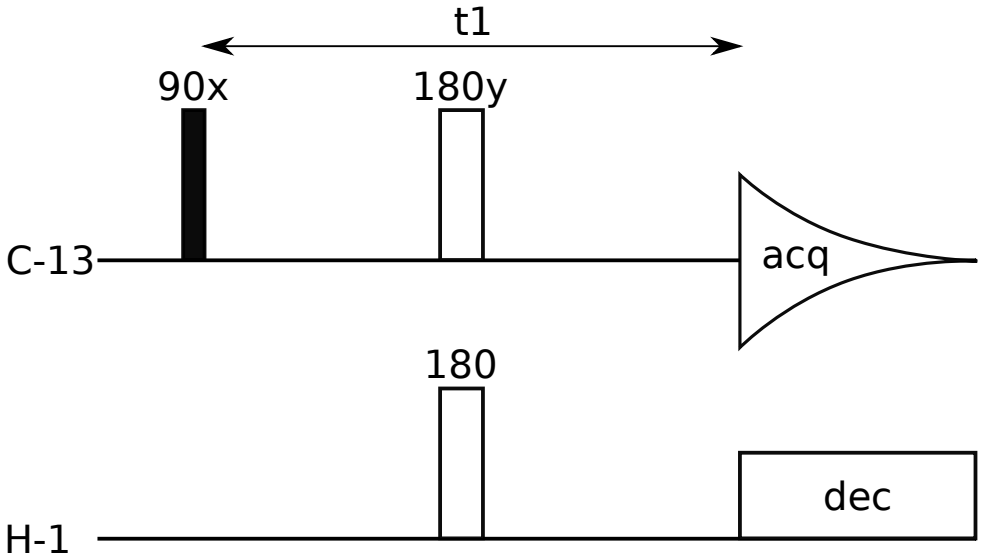

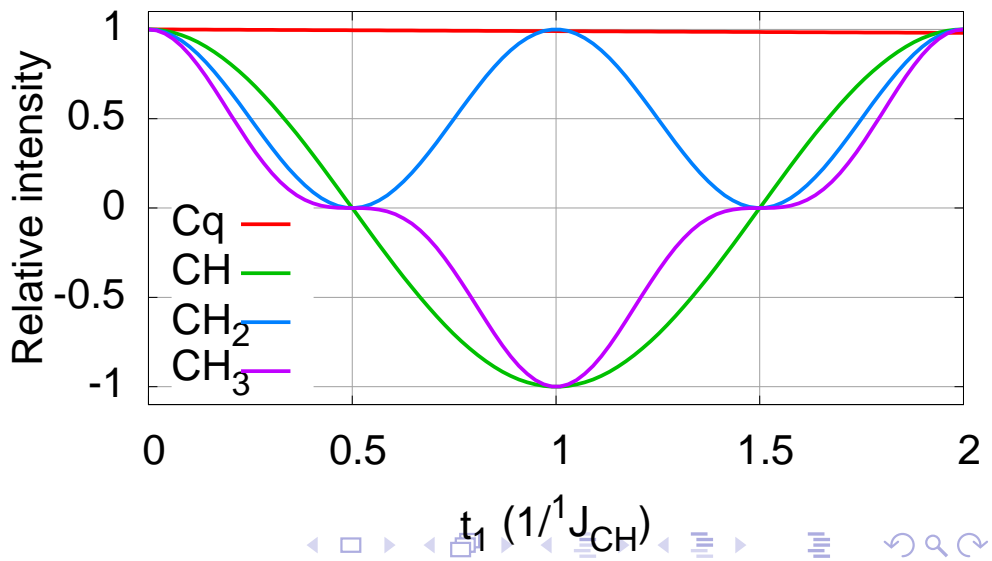

based on heteronuclear spin-echo

- $t_1 = 1/{}^1J_{CH}$

phase of ^{13}C signals resolved according to number of attached ^1H

- Cq, CH_2 positive
- CH, CH_3 negative

Different $^1J_{CH} \implies$ different intensities

^{13}C APT Cinnamic acid

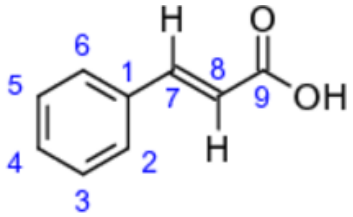

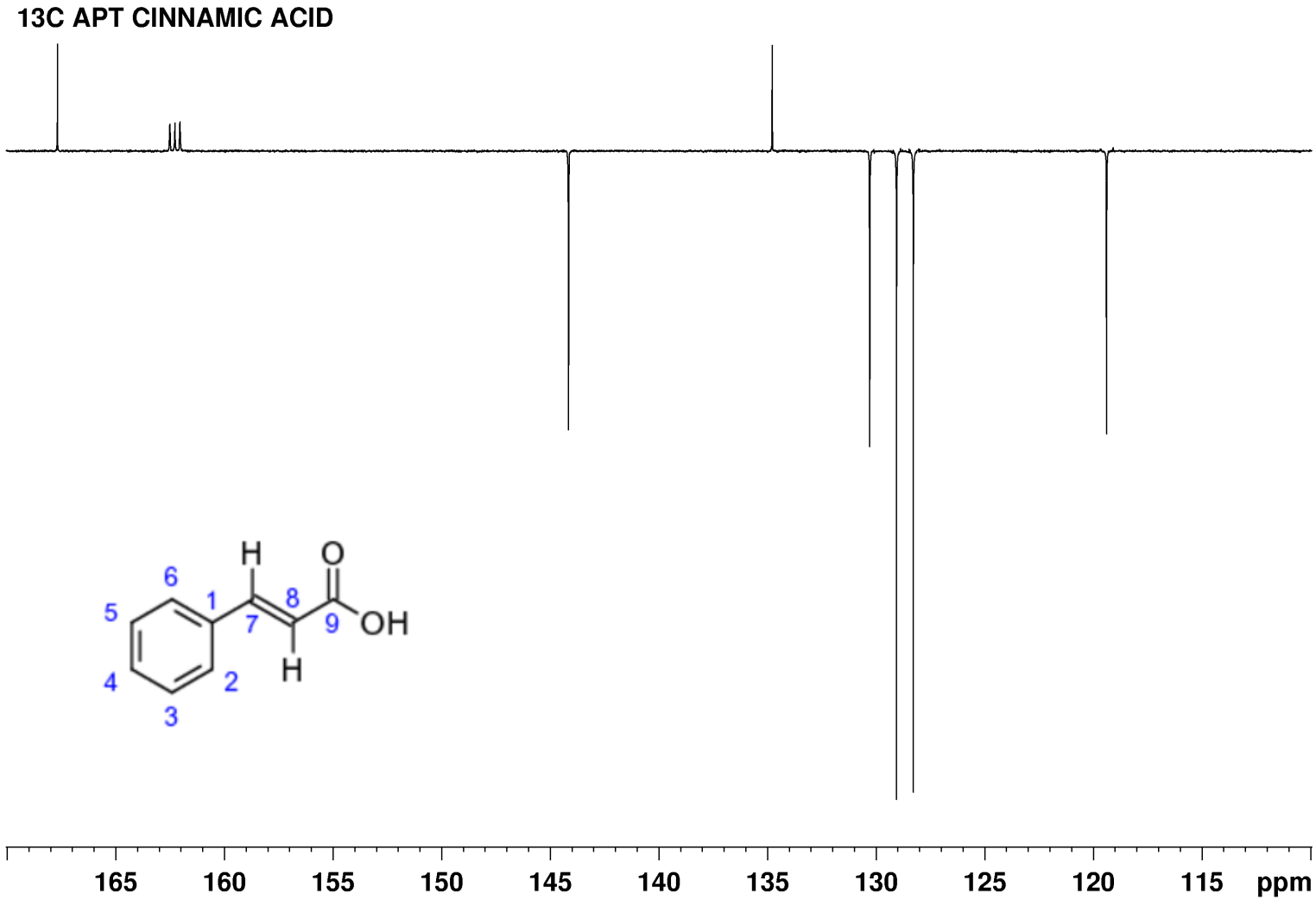

^{13}C APT Cinnamic acid

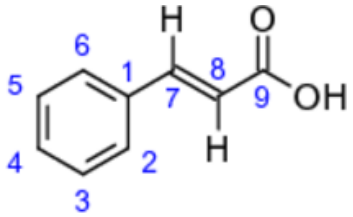

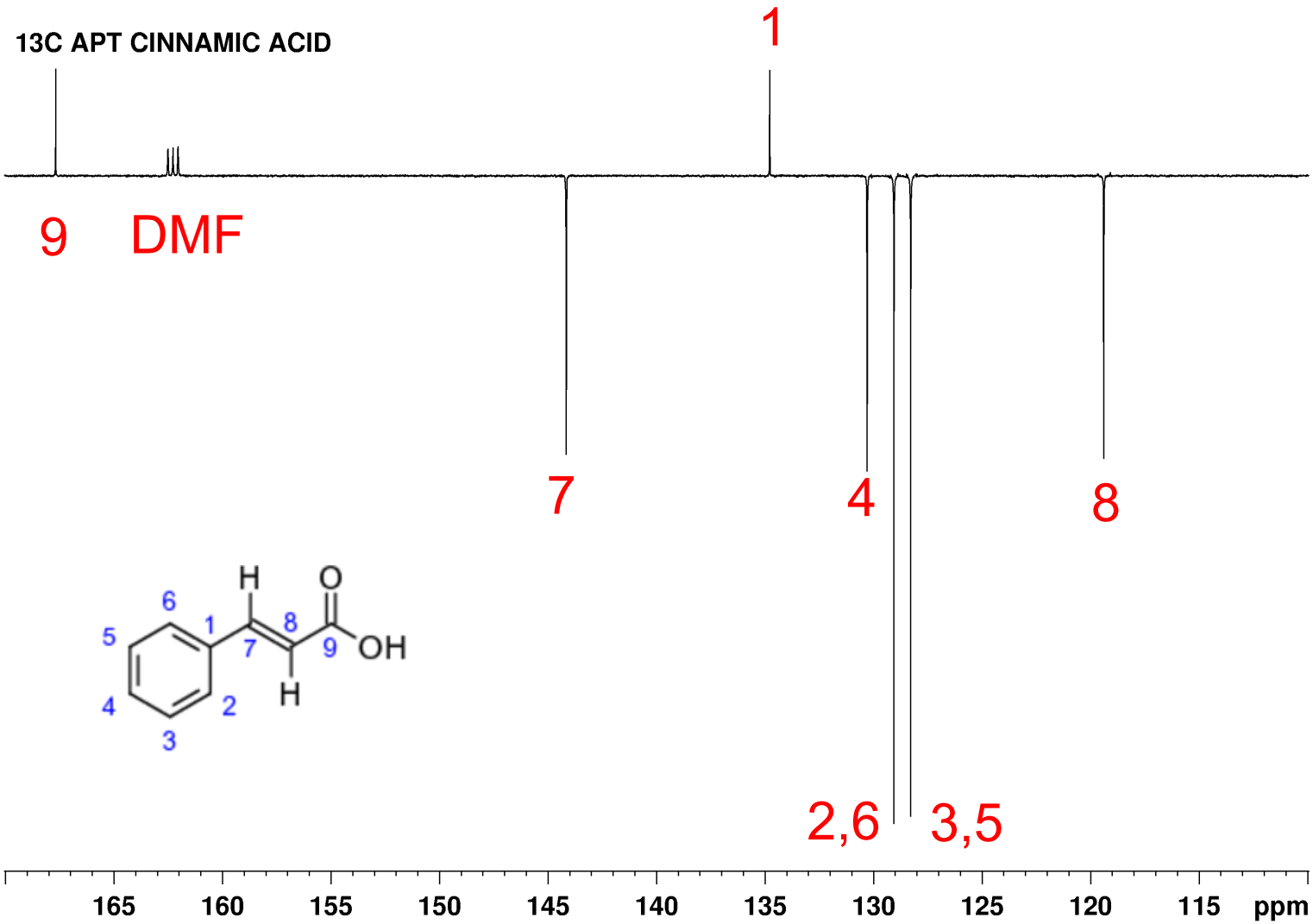

^{13}C APT Nicotine

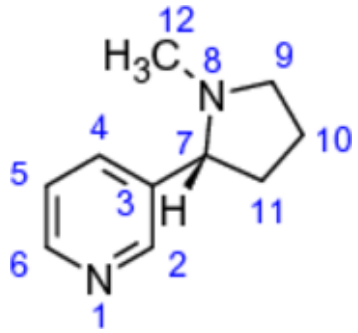

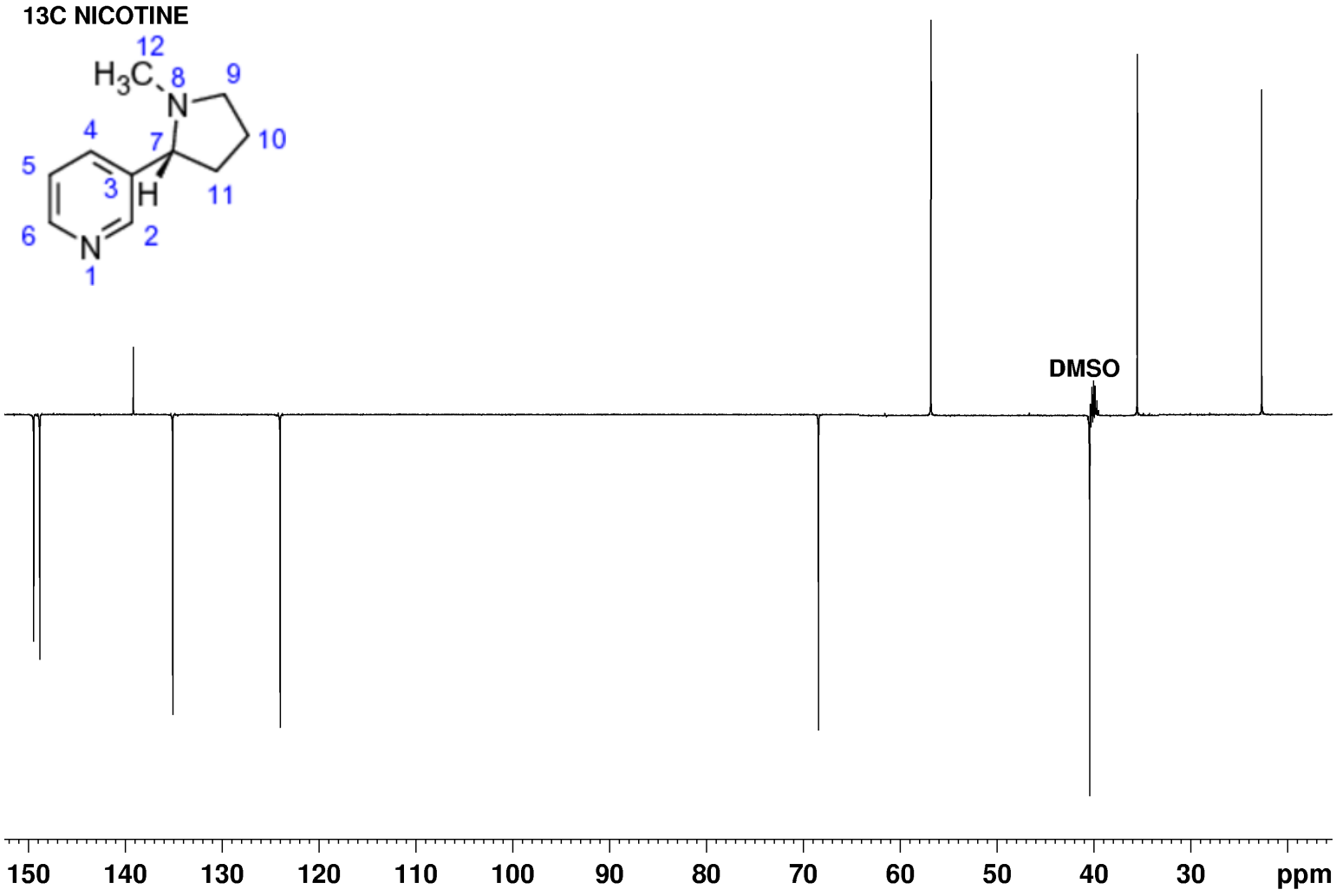

^{13}C APT Nicotine

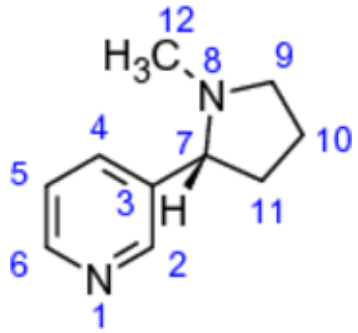

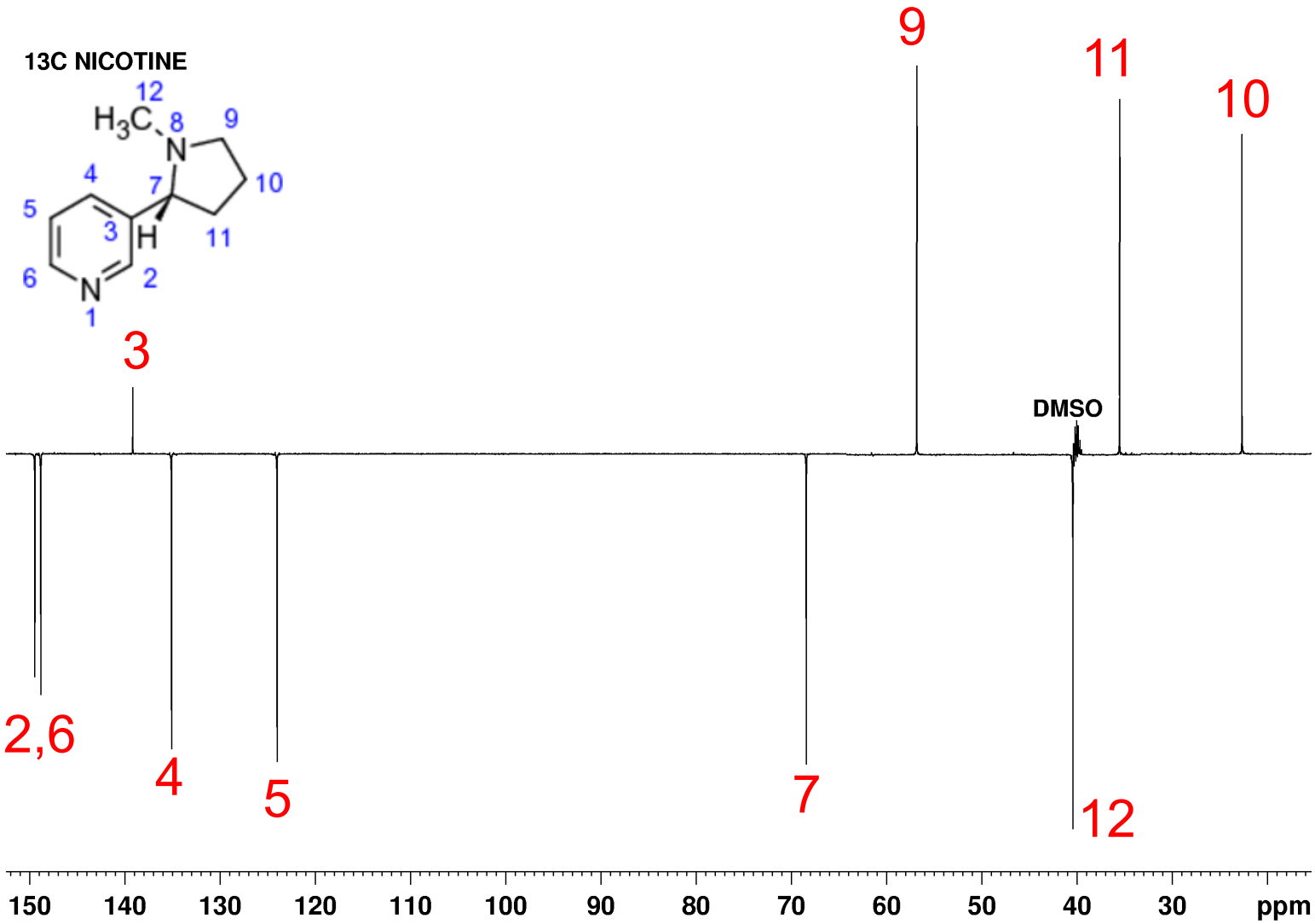

DEPT experiment

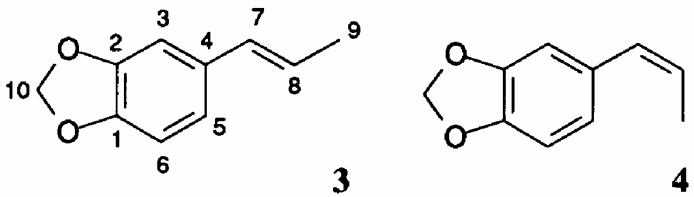

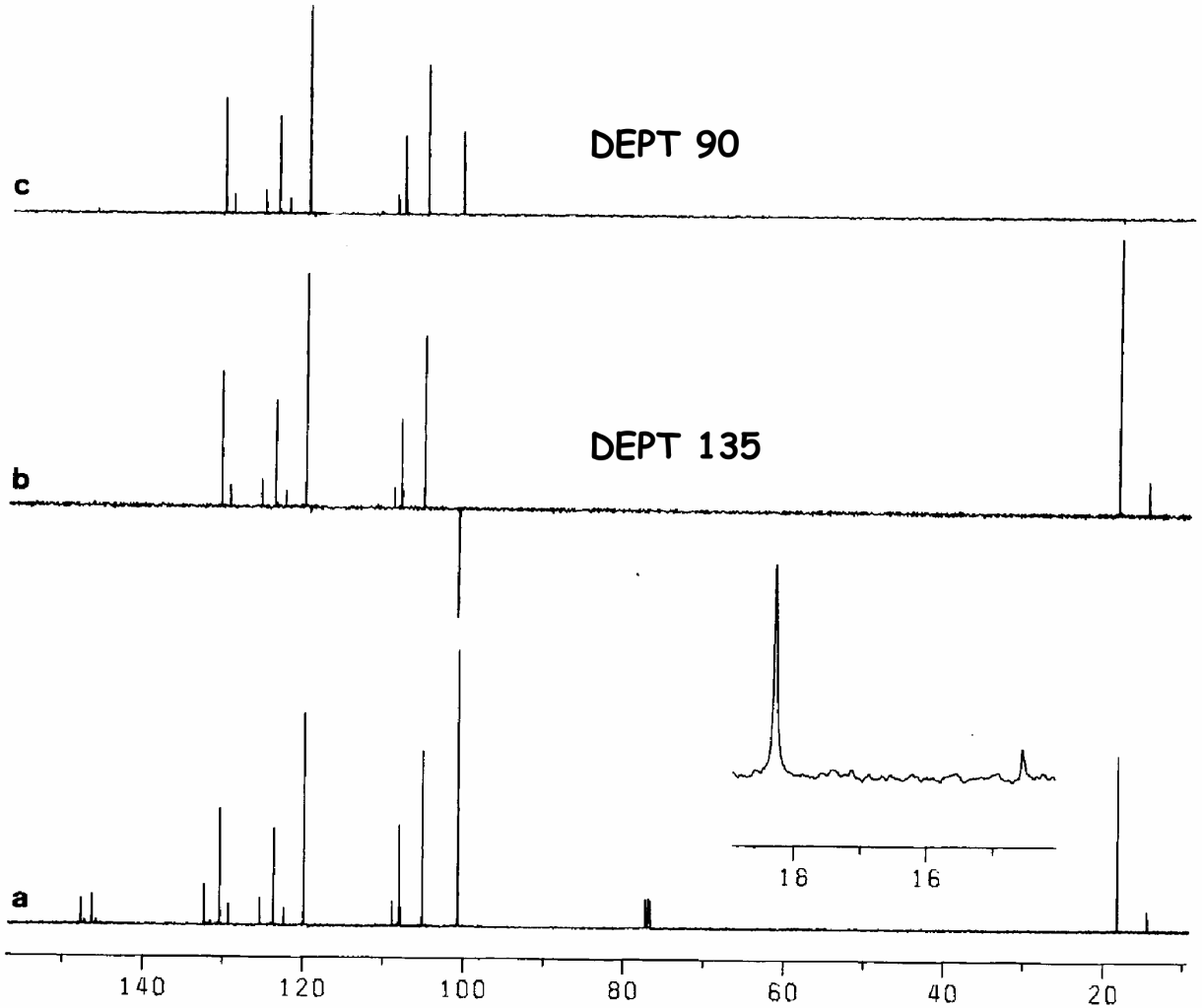

Fig. 3.3. (a) ^{1}H broad-band decoupled ^{13}C NMR spectrum of a mixture of **3** and **4** in $CDCl_3$. Traces (b) and (c) are DEPT spectra.

Which is the major product? Assign the signals as far as possible. Why does the signal at $\delta = 100.8$ exist in the spectrum 3.3.c, although its intensity should be zero?

DEPT experiment

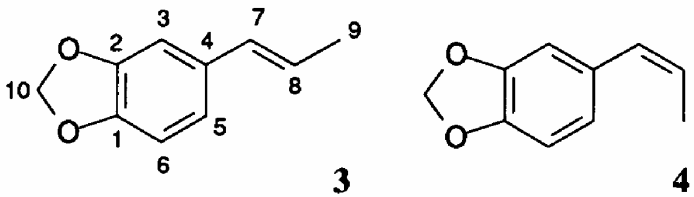

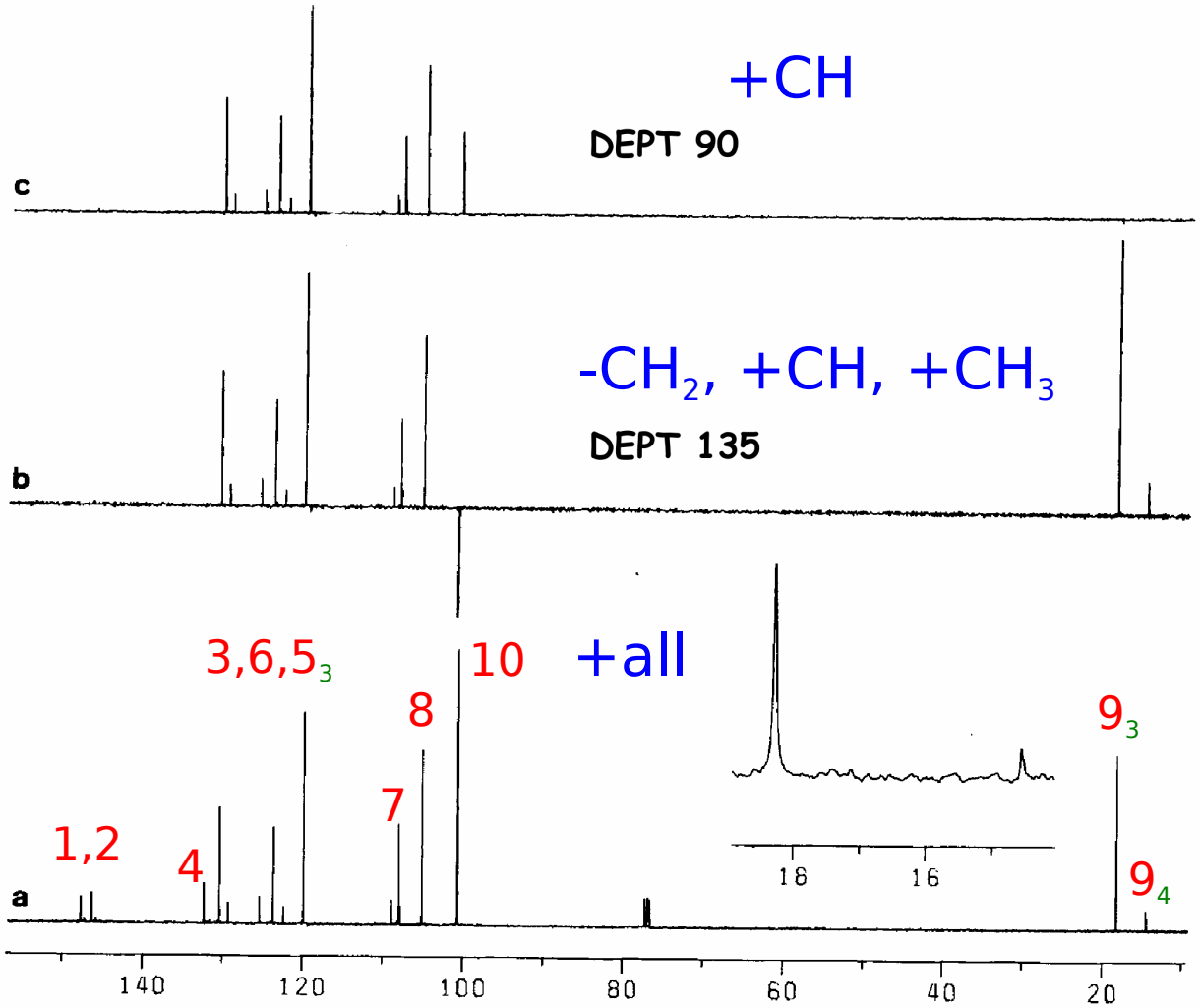

Fig. 3.3. (a) ^{1}H broad-band decoupled ^{13}C NMR spectrum of a mixture of **3** and **4** in $CDCl_3$. Traces (b) and (c) are DEPT spectra.

Which is the major product? Assign the signals as far as possible. Why does the signal at $\delta = 100.8$ exist in the spectrum 3.3.c, although its intensity should be zero?

Next topic

2D NMR - homonuclear experiments